Worksheet- Numeracy -1 More than (Addition)

Tick the Number that is one more than the number of objects given in the picture.

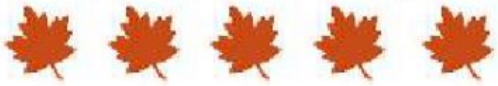	6	2	4
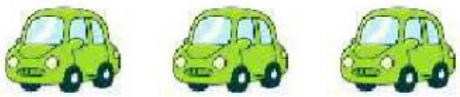	4	1	3
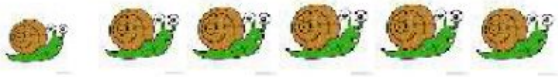	10	4	7
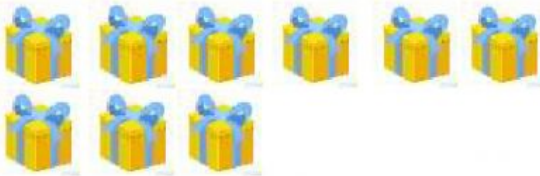	6	10	2
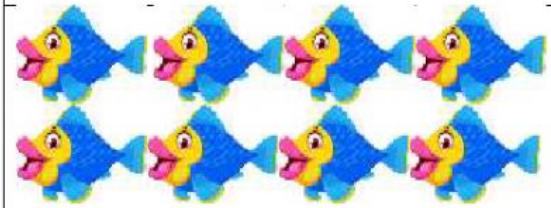	9	1	5

LIVEWORKSHEETS