SUMAS DE NÚMEROS HASTA EL 50

1. Escriba los resultados de las siguientes operaciones

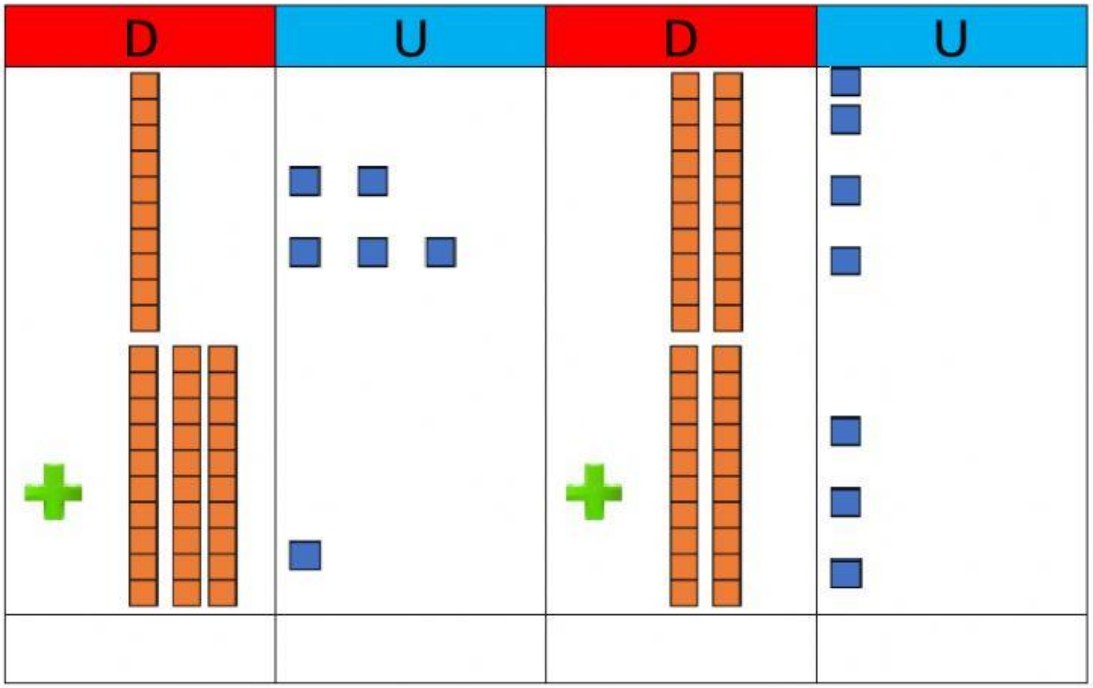

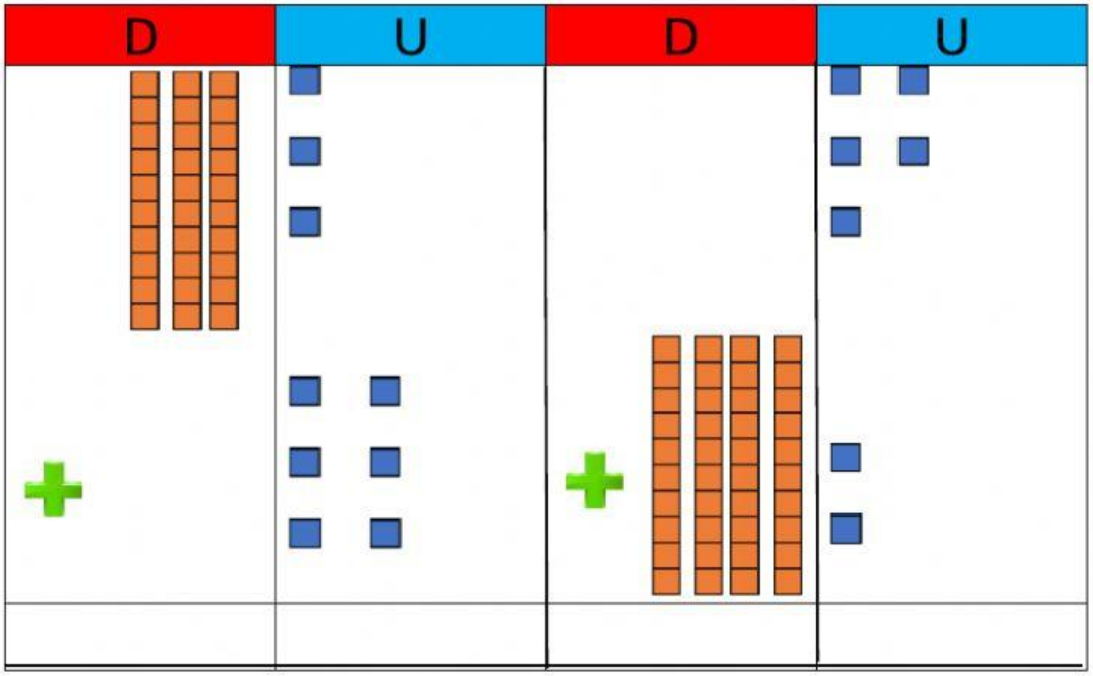

LIVEWORKSHEETS

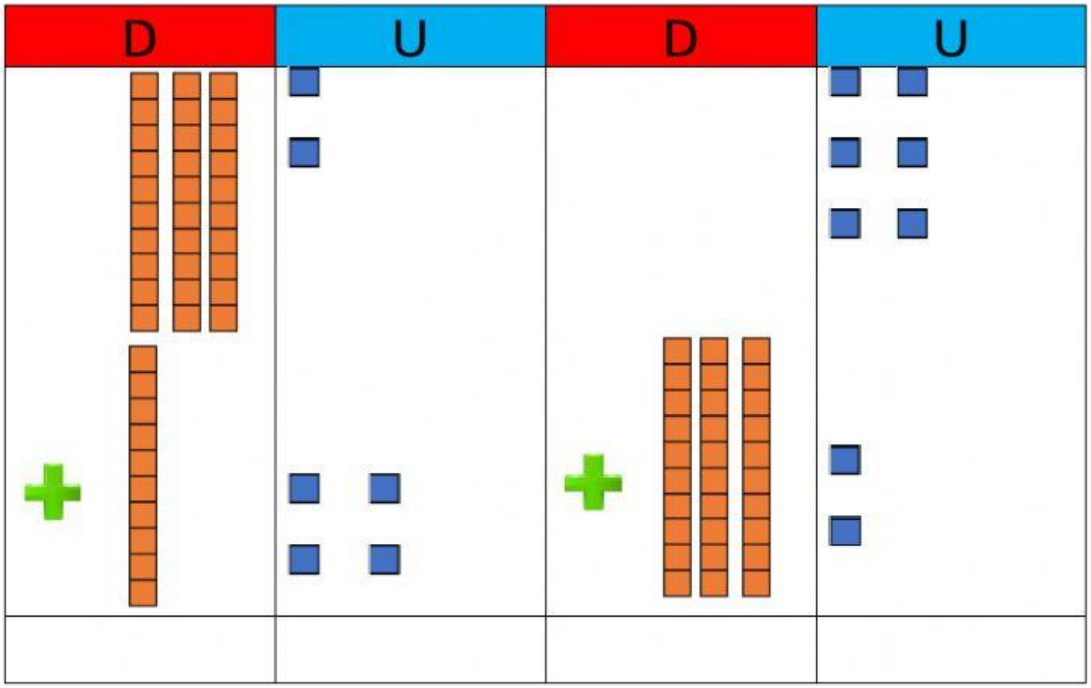

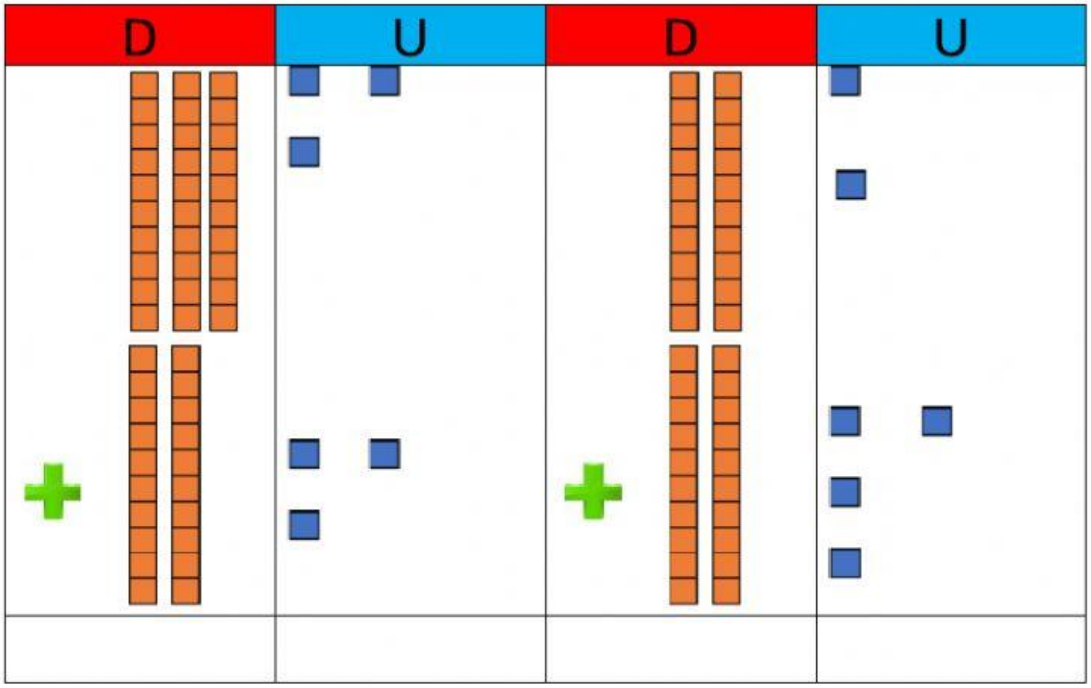

LIVEWORKSHEETS