# Polygons: Area of Compound Shapes

Name: _____ Nos: ___ Grade: __

## Question 1: Work out the area of each of these shapes.

(a)

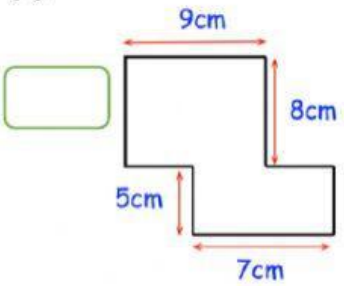


(b)

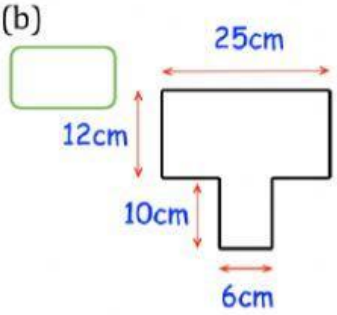


(c)

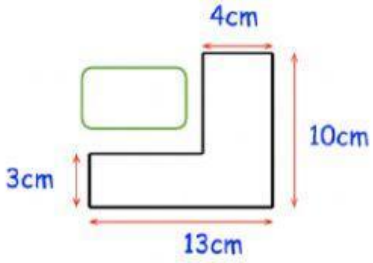


(d)

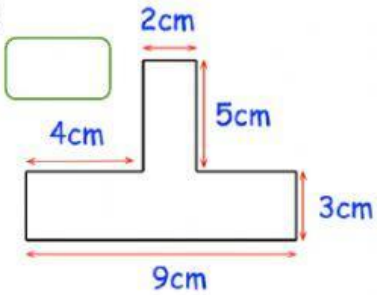


(e)

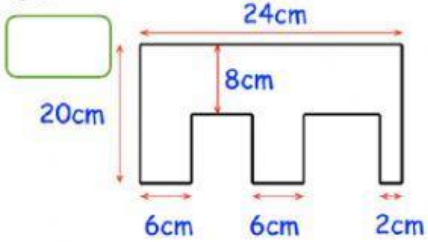


(f)

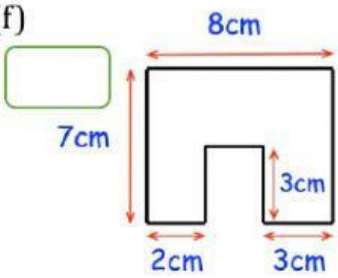


## Drag all your answers from the table below

| $360cm^2$ | $47cm^2$ | $205cm^2$ | $107cm^2$ |
|---|---|---|---|
| $67cm^2$ | $1820cm^2$ | $360cm^2$ | $37cm^2$ |

## Question 2: Work out the area of each of these shapes.

(a)

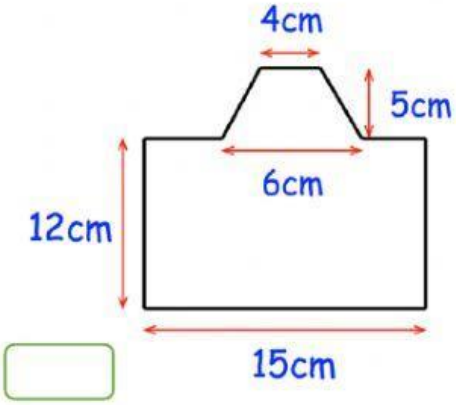


(b)

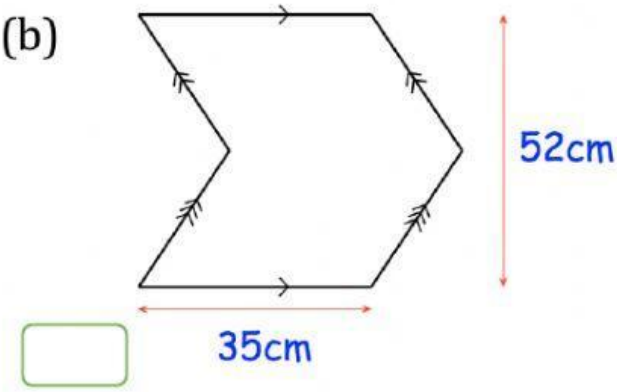


**Upload your Image after you've checked your answers via Class Point or Line Id: gpower11. By T.OJO**

LIVEWORKSHEETS