Science review / Grade 1 / Term 3

1	It used to measure the liquid :		
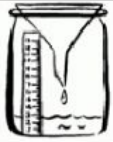	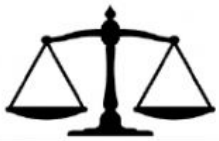	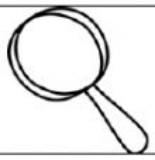	

2	It used to enlarge the small objects:		
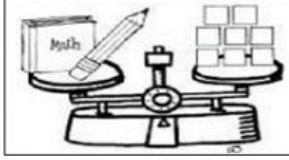	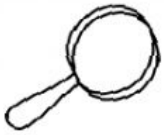	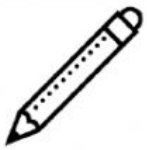	

3	One of the properties of this cup 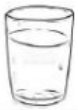		
rough	squashy	smooth	

4	It used to measure the temperature :		
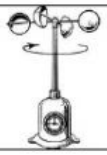	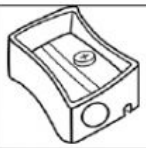	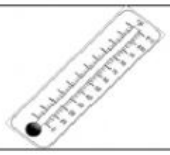	

5	One of these is a solid :		
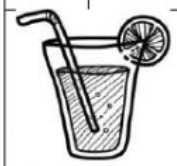	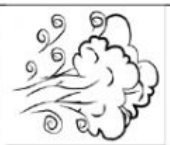	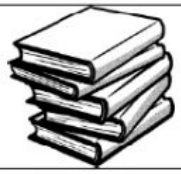	

LIVEWORKSHEETS

6	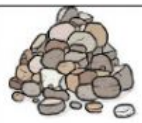 One of the properties of this rocks	
elastic	flexible	hard

Write each object under the correct type of matter

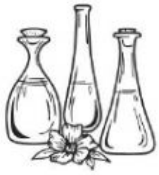	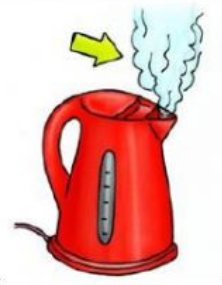	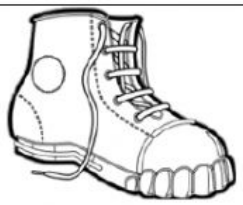	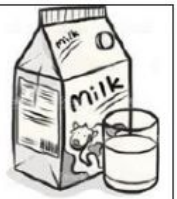
Oil	**Water vapor**	**shoe**	**milk**
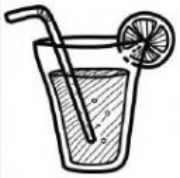	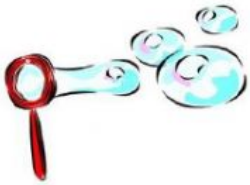	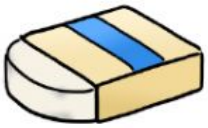	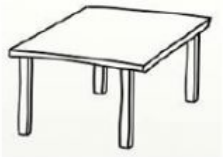
juice	**bubbles**	**eraser**	**table**

Solid	Liquid	Gas
.....	.....	.....
.....	.....	.....
.....	.....	.....

LIVEWORKSHEETS

Match between the tool and its picture:

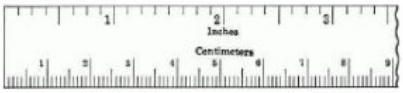

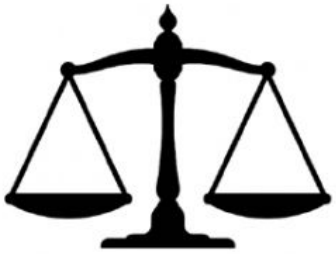

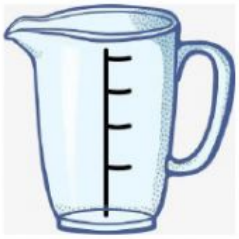

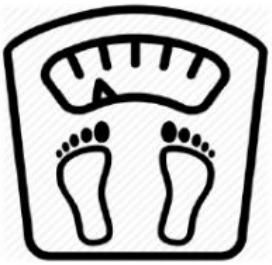

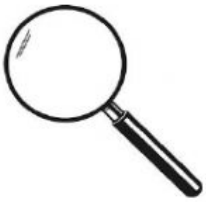

Balance

Ruler

Measuring cup

Magnifier

Electronic balance

LIVEWORKSHEETS