MATHEMATICS YEAR 1
UNIT 8: DATA

NAME : _____ CLASS : _____

A. Complete the table below and answer the questions.

5	8	10	14

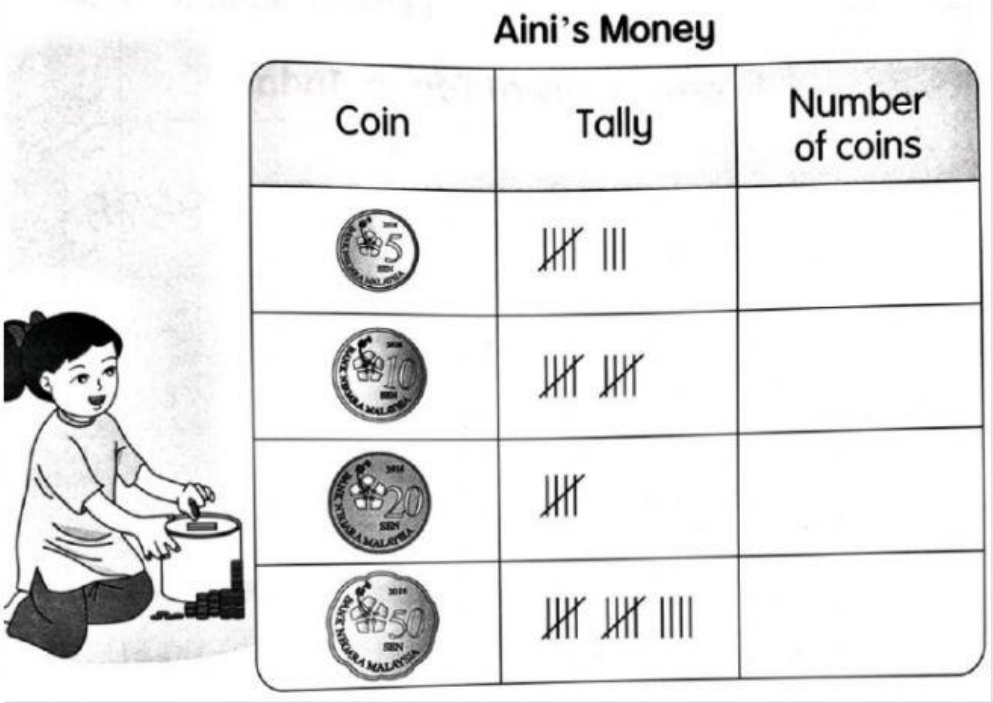

Aini's Money

Coin	Tally	Number of coins
5 sen	𝍸 III	
10 sen	𝍸 𝍸	
20 sen	𝍸	
50 sen	𝍸 𝍸 IIII	

a) There are [ ] 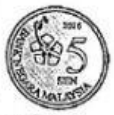 in her money box.

b) The number of 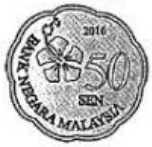 is [ ].

c) The number of [ ] sen coin is the most.

d) The number of [ ] sen coin is the least.

e) There are [ ] types of coins in Aini's money box.

LIVEWORKSHEETS

B. Complete the sentences.

Flower Plants at Taman Indah

Hibiscus	
Jasmine	
Rose	
Orchid	

represents 1 flower plant

a represents _____.

b The number of is _____.

c The most number of flower plant is _____.

d The least number of flower plant is _____.

LIVEWORKSHEETS

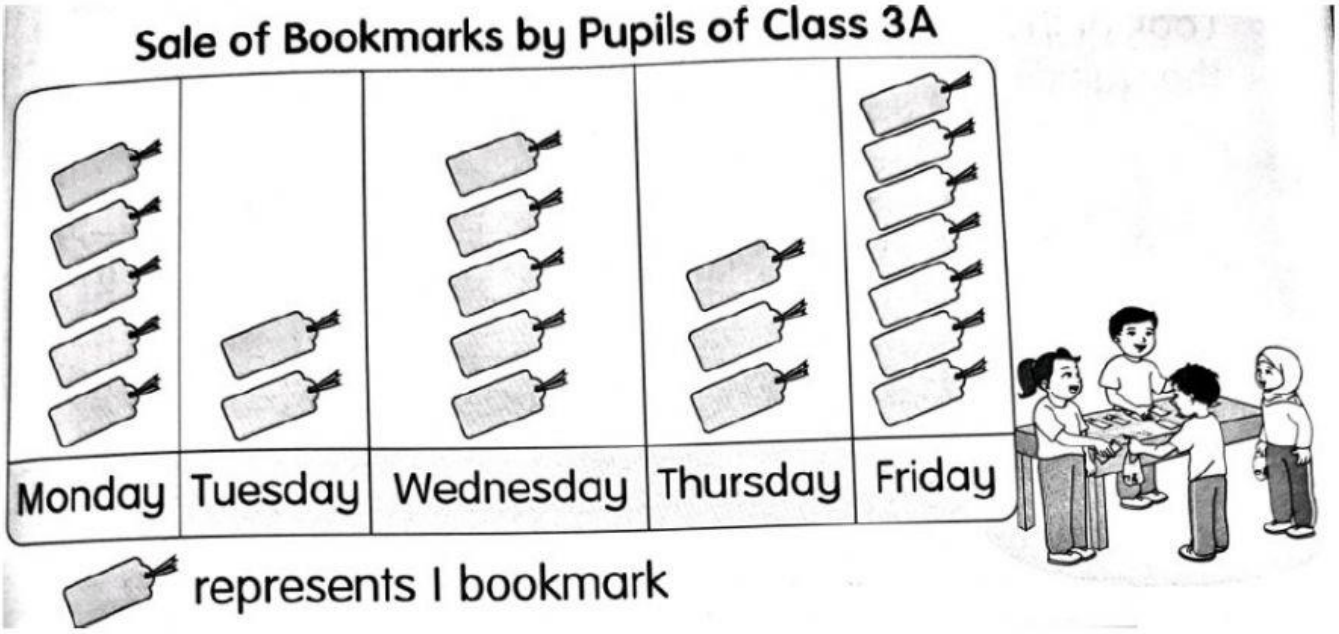

C. Look at the pictograph. Answer the questions below.

(a) The pupils of Class 3A sold bookmarks for ☐ days.

(b) The number of bookmarks sold each day is:

Monday ☐ Tuesday ☐ Wednesday ☐

Thursday ☐ Friday ☐

(c) They sold the most bookmarks on ☐ and the number sold is ☐.

(d) The two days that they sold the same number of bookmarks are ☐ and ☐.

LIVEWORKSHEETS