Coins

Counting pennies, nickels and dimes

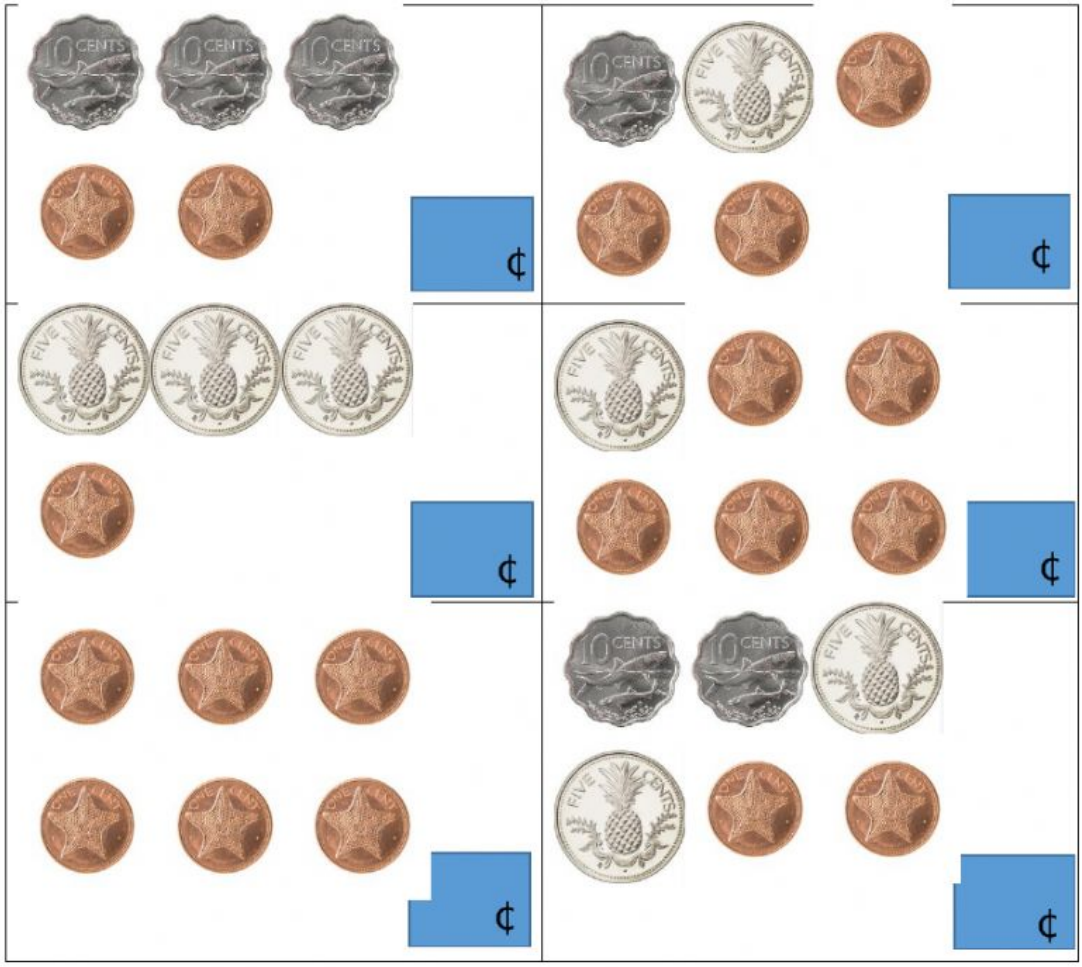

Directions: Count the coins. Write how much in each box**.**

penny= 1 **nickel= 5** **dimes= 10**