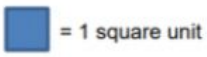

If each of the square is 1 square unit (shown below), find the area for the rectangles shown below.

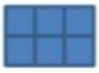	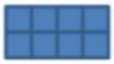
_____	_____
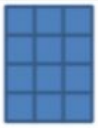	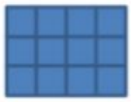
_____	_____
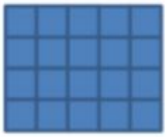	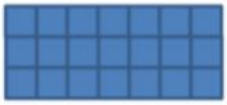
_____	_____

LIVEWORKSHEETS