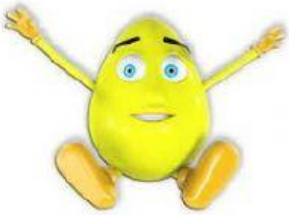
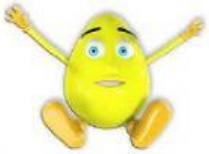
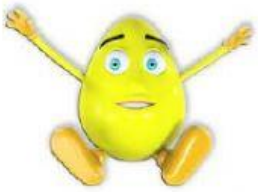

Name: **Date:**

Adding Eggs – Worksheet 1

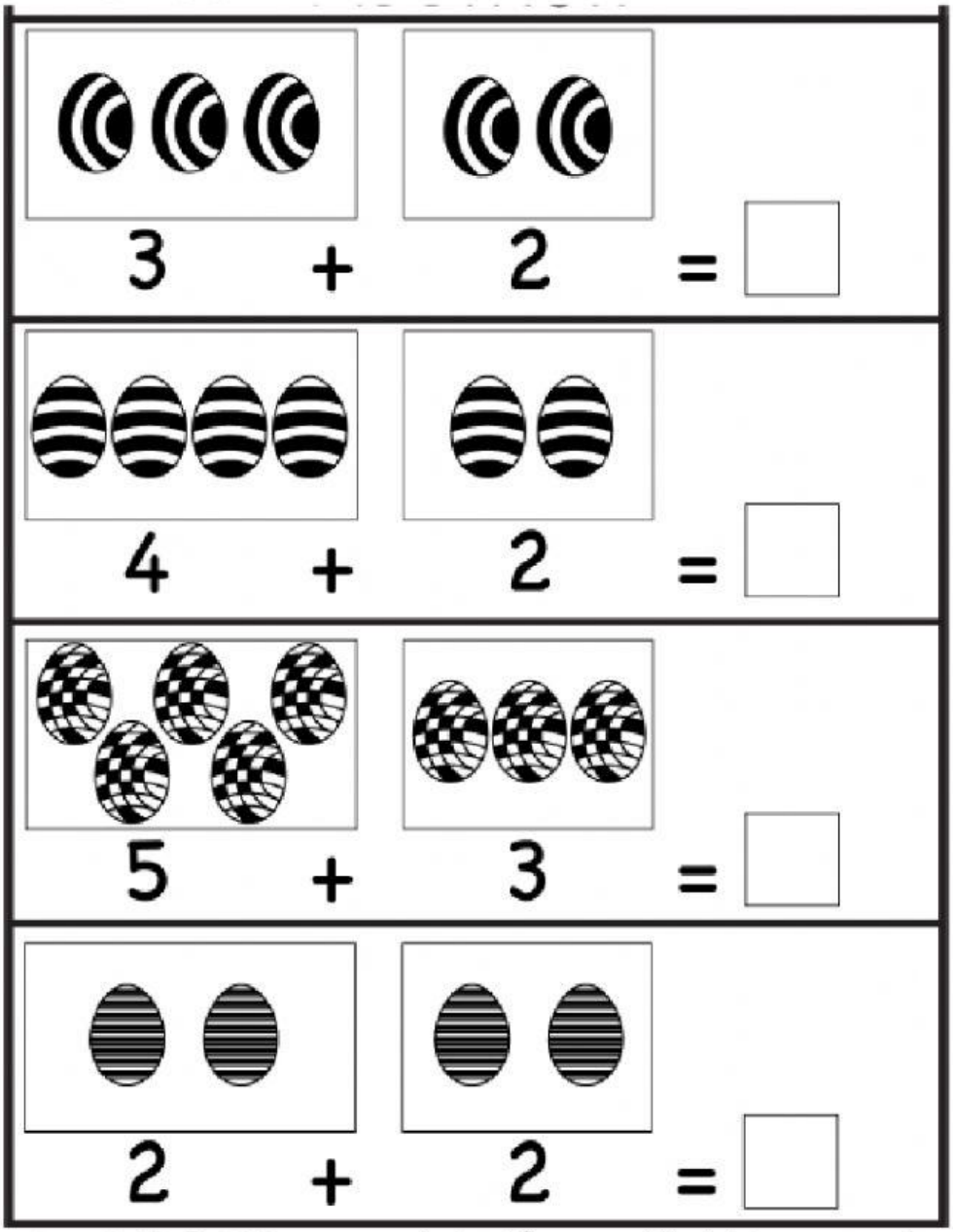

LIVEWORKSHEETS

LIVEWORKSHEETS