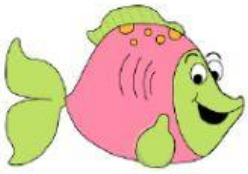
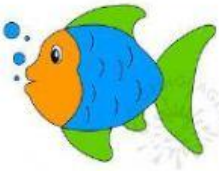
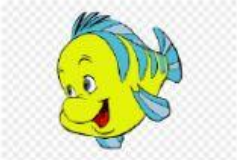

Name: **Date:**

How many Fish - Worksheet 4

Addition		
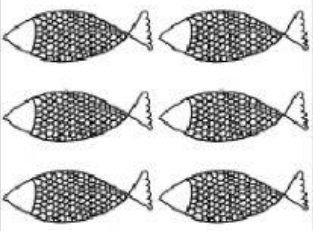	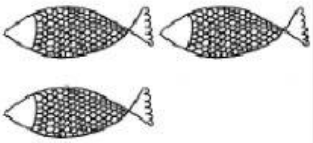	6+3=
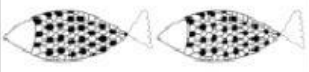	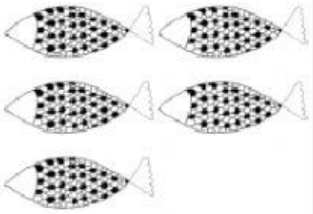	2+5=
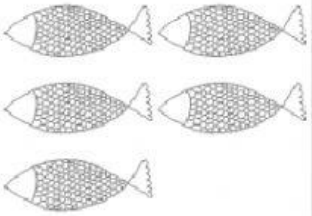	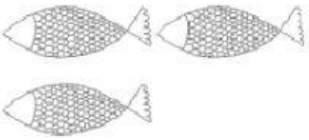	5+3=
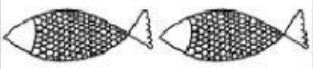	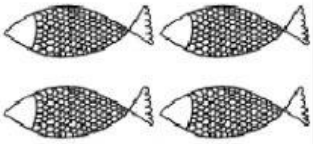	2+4=
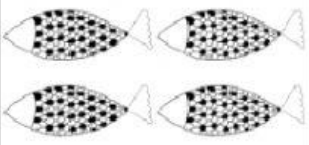	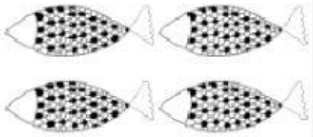	4+4=

LIVEWORKSHEETS