Pennies Word Problems

1.

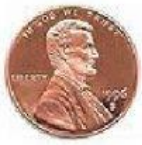

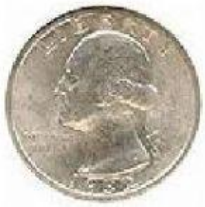

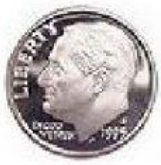

Click on the penny.

2. How much is a penny?

10¢ 25¢ 1¢

cat	ball	car	tractor
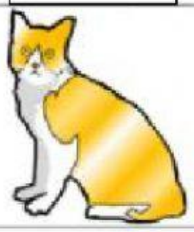	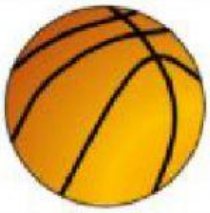	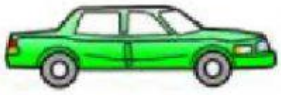	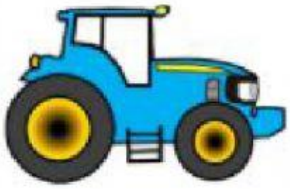
3¢	8¢	5¢	10¢

3. Which toy cost the least? _____

4. Which toy cost the most? _____

5. How much does the car and ball cost?

_____ ¢

LIVEWORKSHEETS