MATHEMATICS

Name:

Worksheet 1

PASAY-MATH-PK-Q2-W1-01

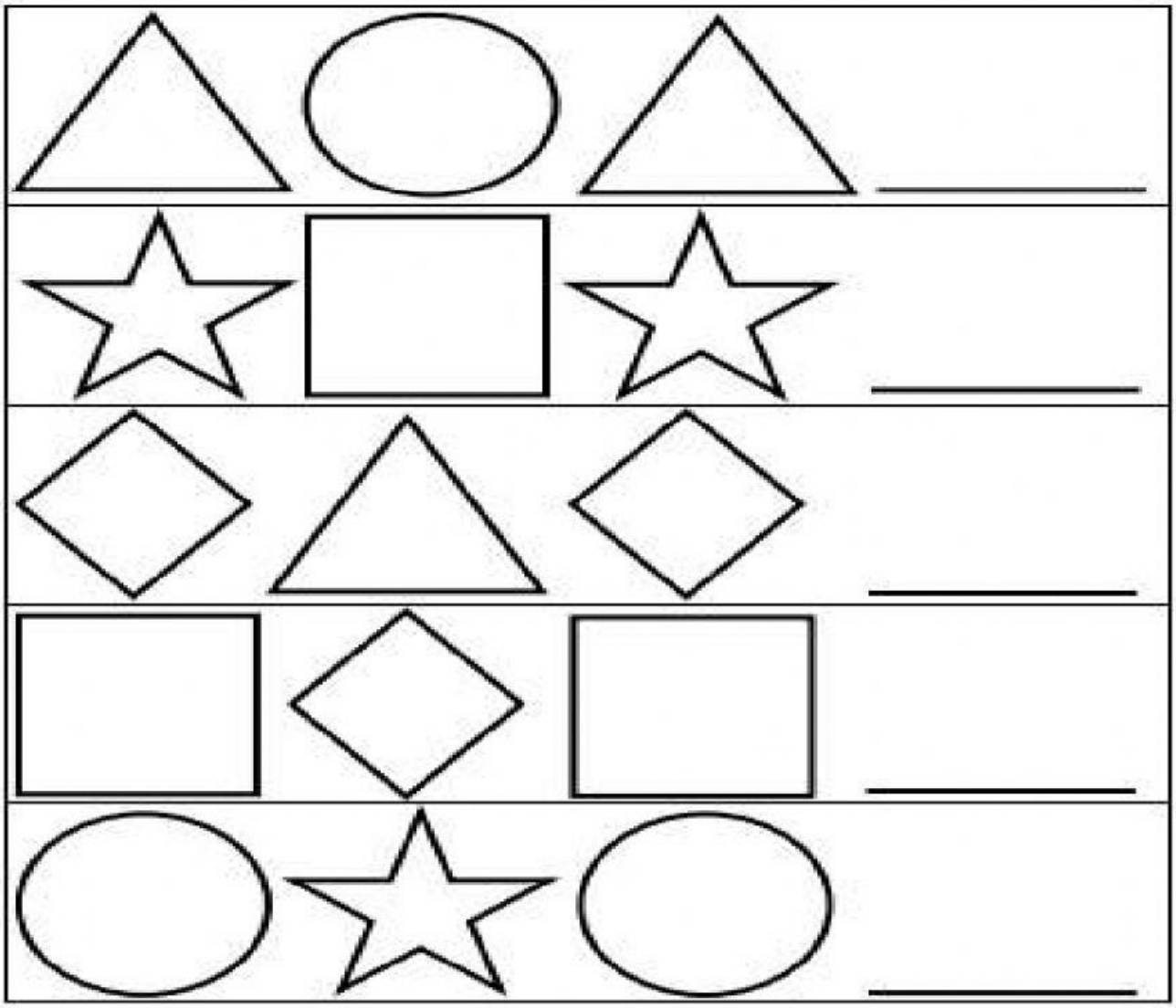

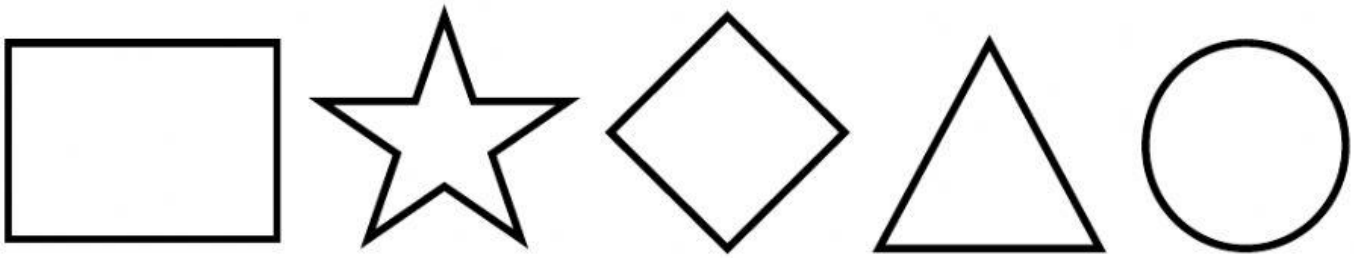

Directions: Look at each pattern below.
Draw the missing shape.

LIVEWORKSHEETS