Calcola l'area dei seguenti cerchi sul quaderno e riporta qui i risultati

| | Dati | A = r x r x 3,14 |
|---|---|---|
| 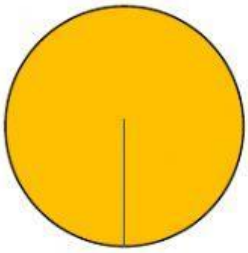 | **Raggio =4cm** | **A= cmq** |
| 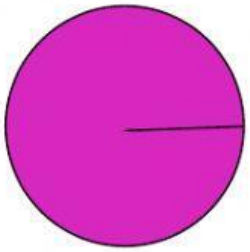 | **Raggio =7cm** | **A= cmq** |
| 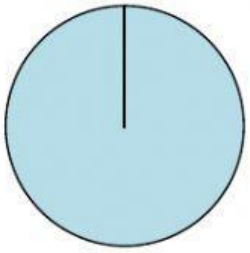 | **Raggio =9cm** | **A= cmq** |
| 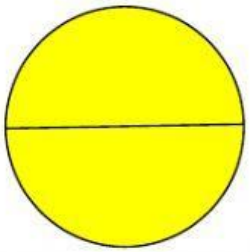 | **Diametro =12cm** | **A= cmq** |
| 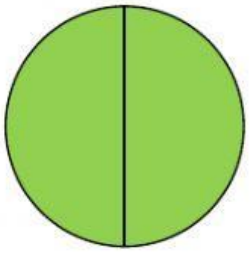 | **Diametro =16cm** | **A= cmq** |

LIVEWORKSHEETS