Name: _____ Gr 4 By MissVOB

Measurement Quiz: Telling and showing time past the hour

What time is it?

Write the time in digital (3:35) and using words (35 minutes past 3 or 25 minutes to 4).

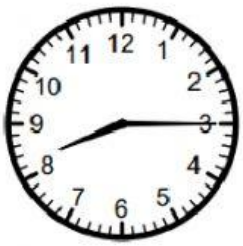

_____

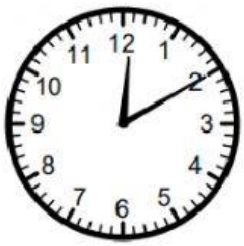

_____

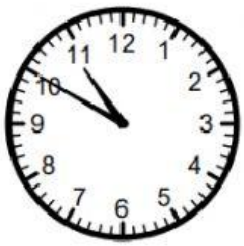

_____

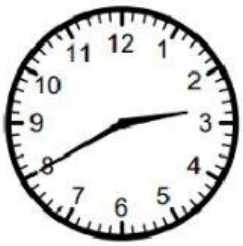

_____

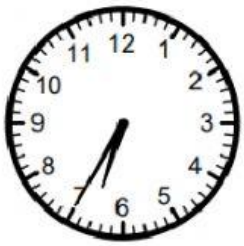

_____

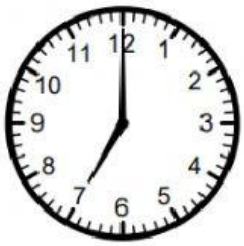

_____

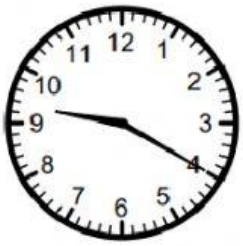

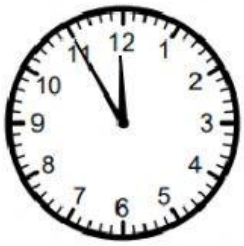

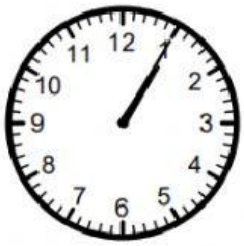

LIVEWORKSHEETS

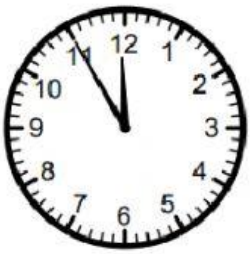

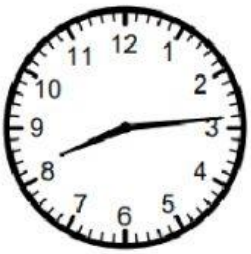

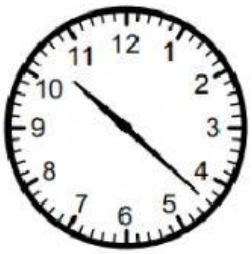

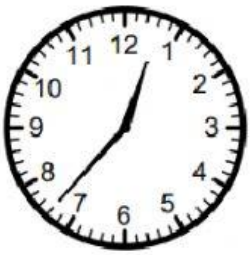

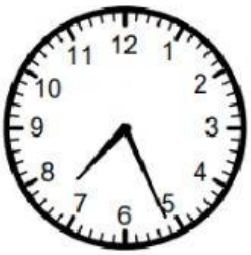

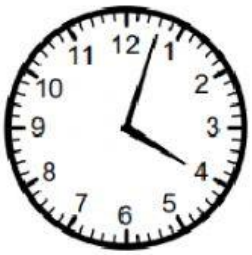

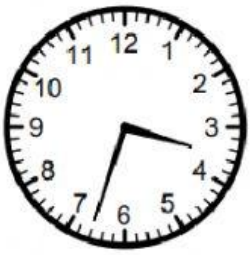

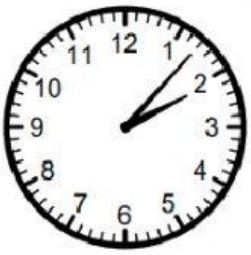

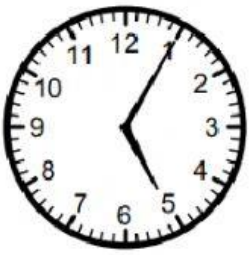

LIVEWORKSHEETS

REMEMBER: THE HOUR HAND MOVES

Draw the Hands on the Clock Face

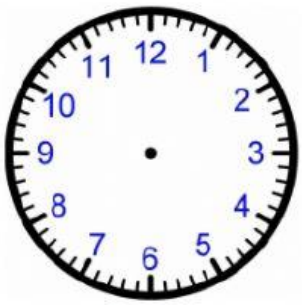

2:40

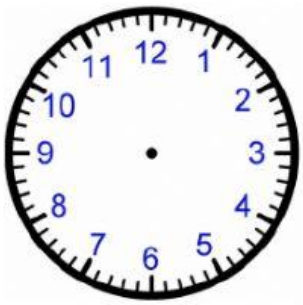

6:15

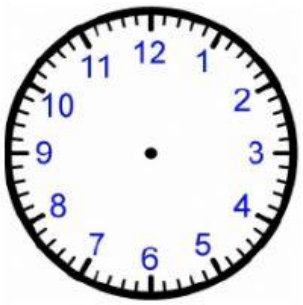

2:45

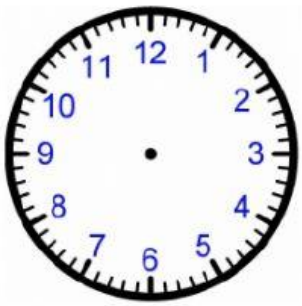

4:30

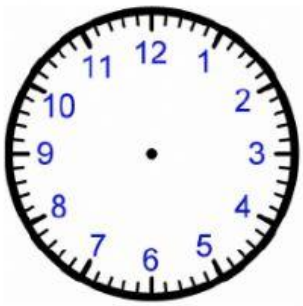

8:50

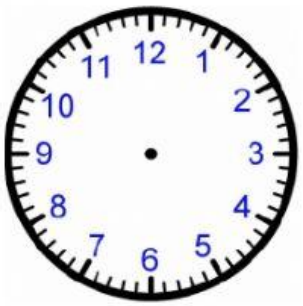

5:35

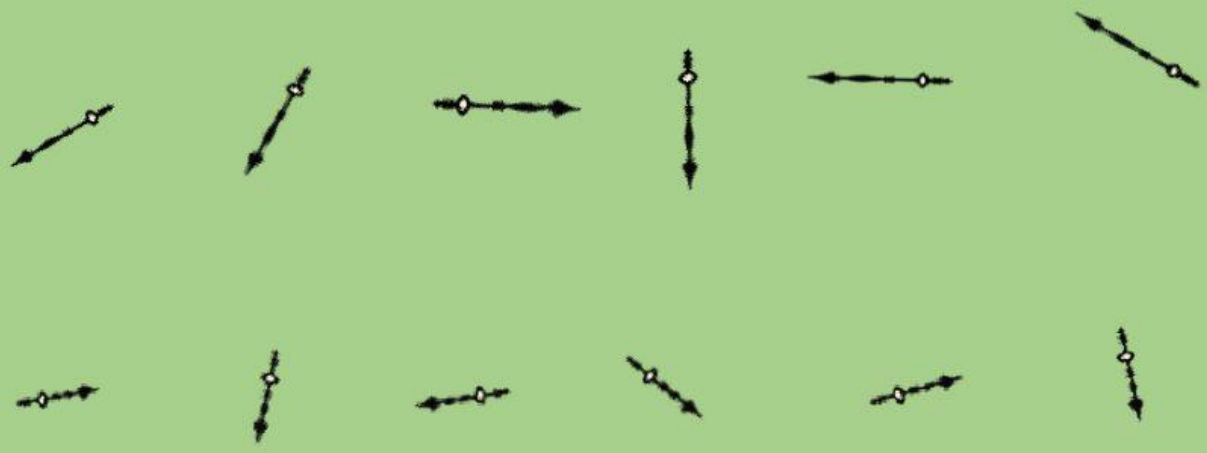

LIVEWORKSHEETS

ten twenty-three

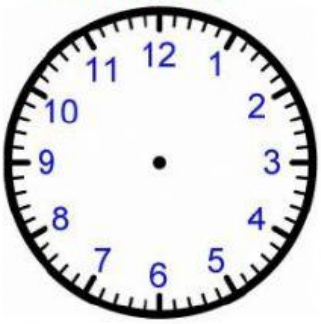

fourteen minutes past six

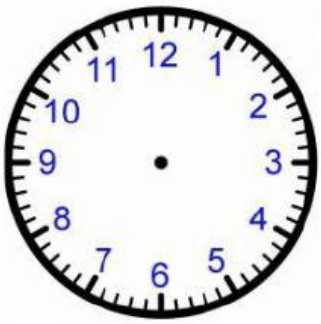

half past nine

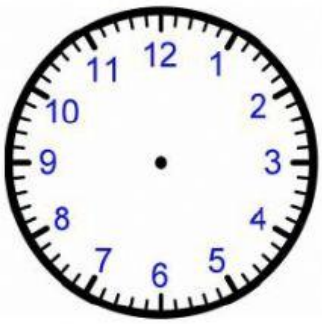

fifty-five minutes past one

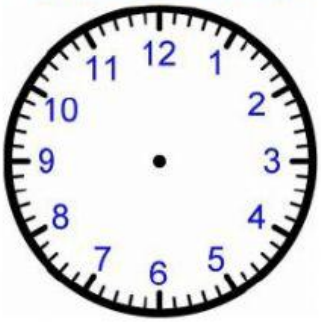

quarter past eleven

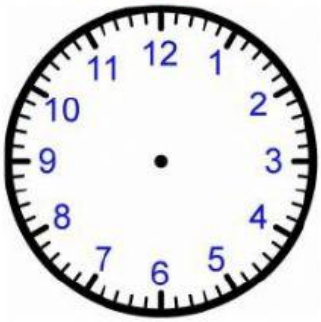

5 minutes past 5

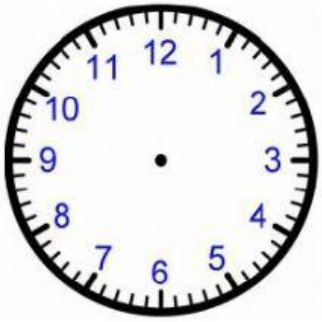

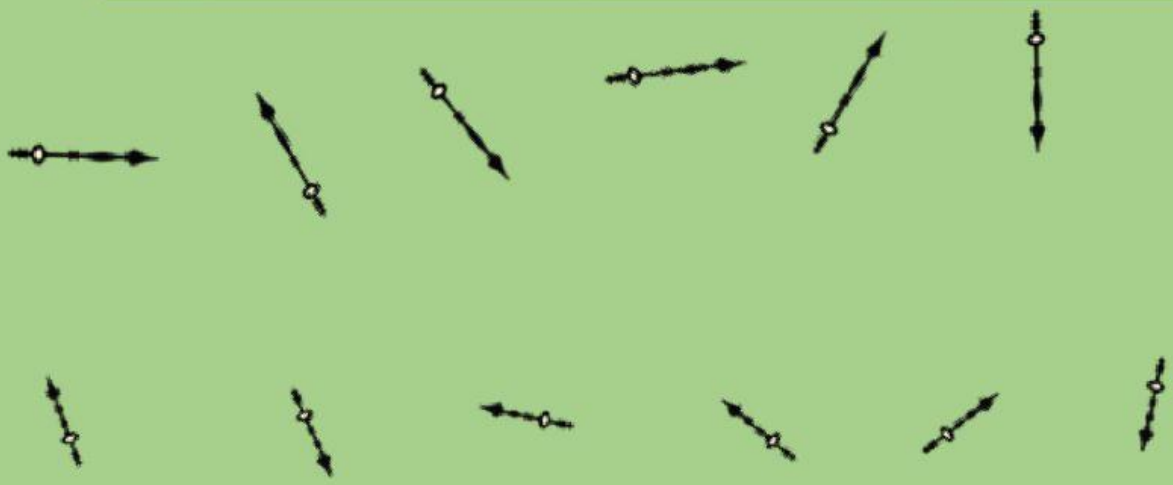

LIVEWORKSHEETS