Name: **Date:**

Mathematics

Telling Time in 5-minute Intervals

Directions: Read each time on the analog clock and write the time in 5-minutes intervals.

Remember! The short hand tells the hour and the long hand tells the minutes.

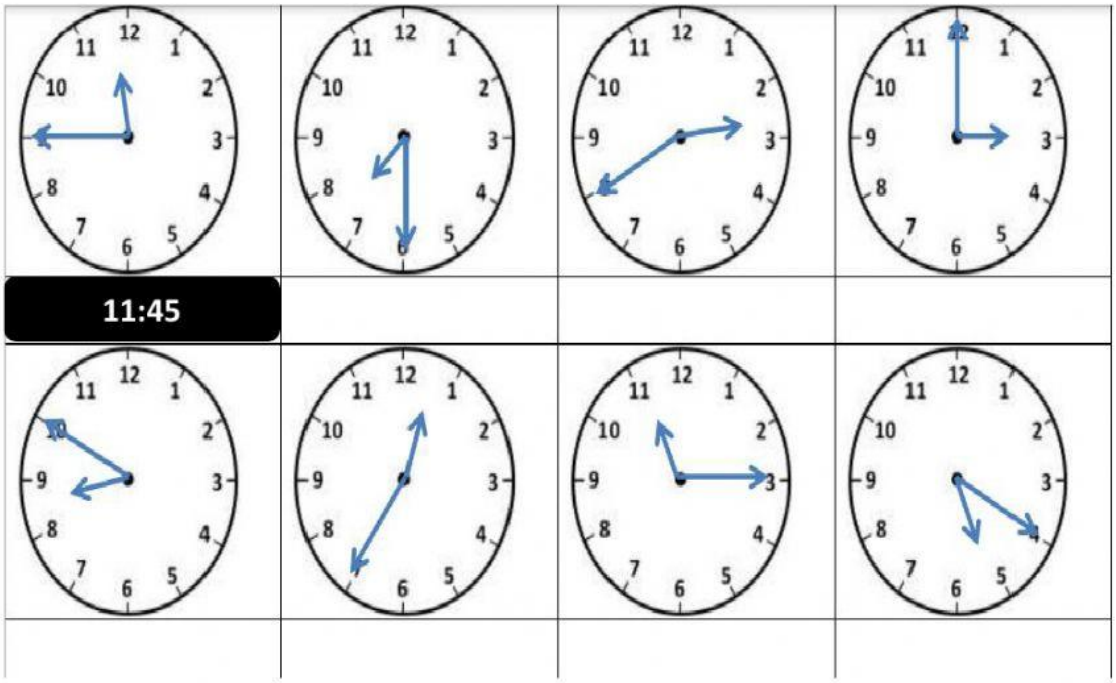

Directions: Match the clocks to its correct time.

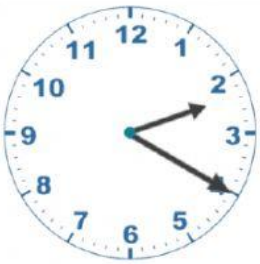

Five to 3

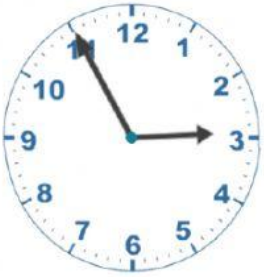

Ten past 11

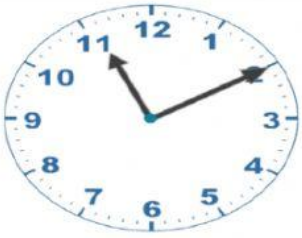

Twenty past 2

LIVEWORKSHEETS