Forms of Energy

- How does ENERGY transform in the following objects?
  Drag and drop the following terms in their corresponding place.

Electrical energy	Mechanical energy	Thermal energy
Chemical energy	Light energy	Electrical energy
Electrical energy	Mechanical energy	Solar energy
Chemical energy	Mechanical energy	Electrical energy

	ENERGY SOURCE	IT TRANSFORMS INTO
AN OVEN 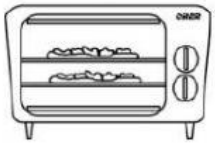	_____	_____
A PANEL 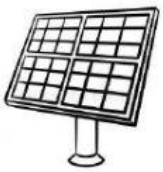	_____	_____
AN APPLE 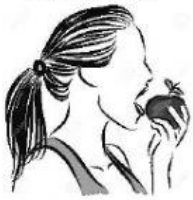	_____	_____
A ROLLER COASTER 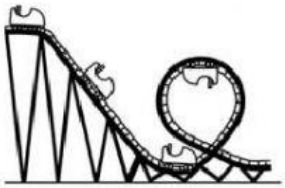	_____	_____

LIVEWORKSHEETS
LIVEWORKSHEETS

A CAR 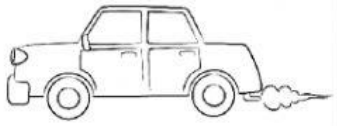	_____	_____
A LAMP 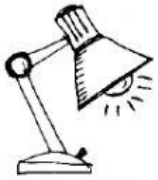	_____	_____

LIVEWORKSHEETS
LIVEWORKSHEETS