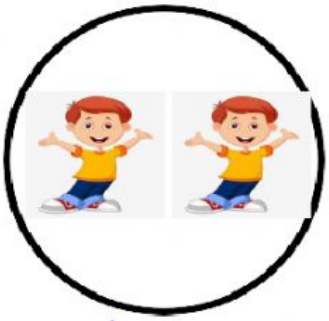

Count the number of items in each set. Choose the number name for your answer:

two
three

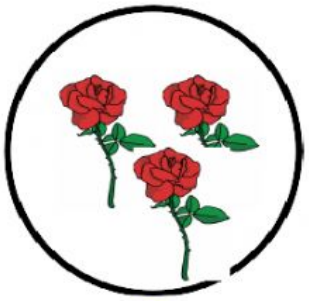

four
three

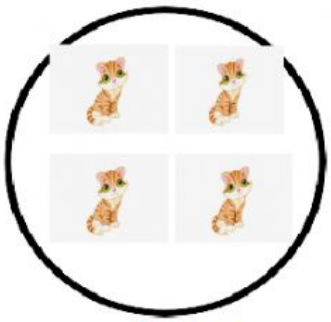

four
three

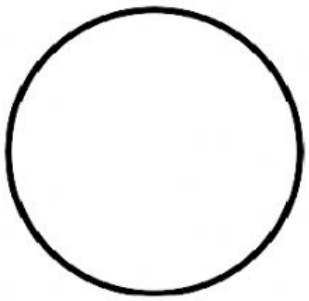

one
zero

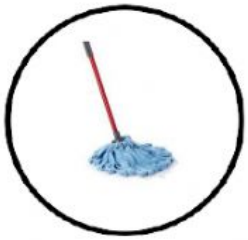

zero
one

LIVEWORKSHEETS