3D or Solid Shapes

Faces, Edges, and Vertices

Complete the table.

Shapes	Number of Faces	Number of Edges	Number of Vertices
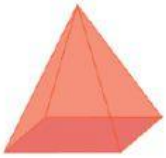 square pyramid			
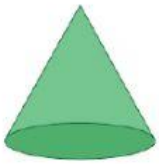 cone			
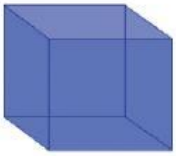 cube			
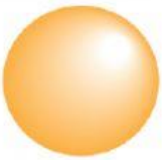 sphere			
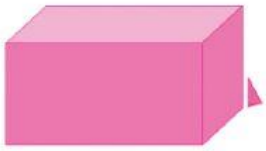 rectangular r prism			
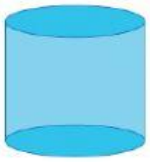 cylinder			

LIVEWORKSHEETS

What's My Name?

Identify the solid shapes choosing their names from the word box.

1)

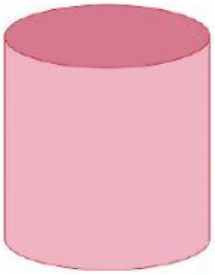

_____

2)

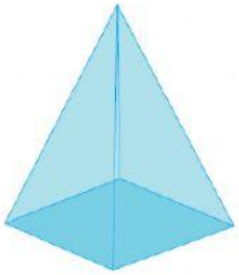

_____

3)

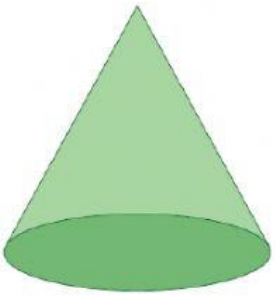

_____

4)

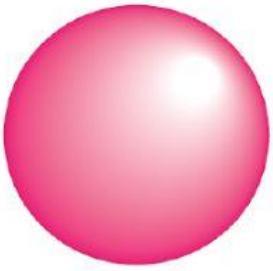

_____

5)

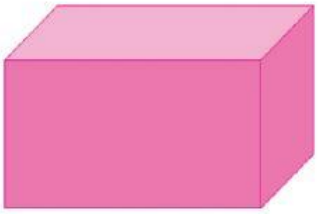

_____

6)

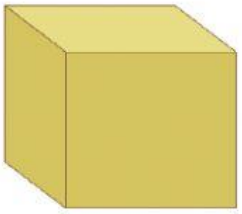

_____

cylinder	cone	square	pyramid
sphere	rectangular prism		cube

LIVEWORKSHEETS

Real life objects

Instructions: Drag the words and match them with the real life shapes.

cone **square pyramid** **cube** **sphere** **cylinder**

rectangular prism

_____

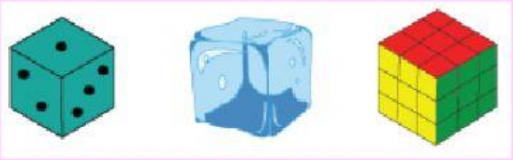

_____

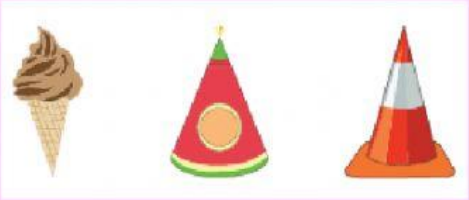

_____

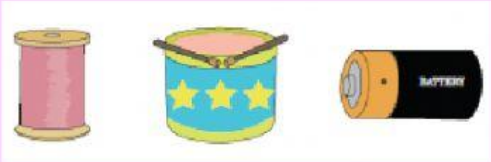

_____

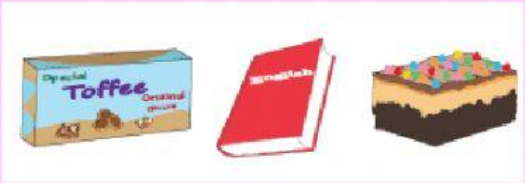

_____

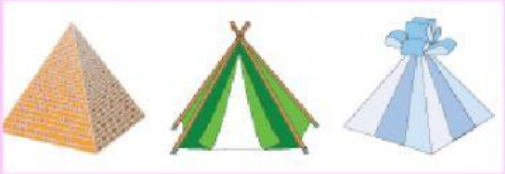

_____

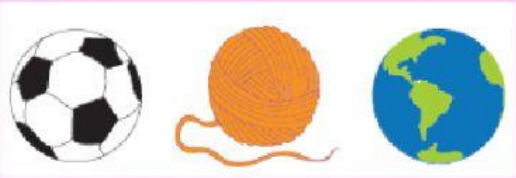

LIVEWORKSHEETS