More Pictograms Activity 1

LIVEWORKSHEETS

More Pictograms Activity 2

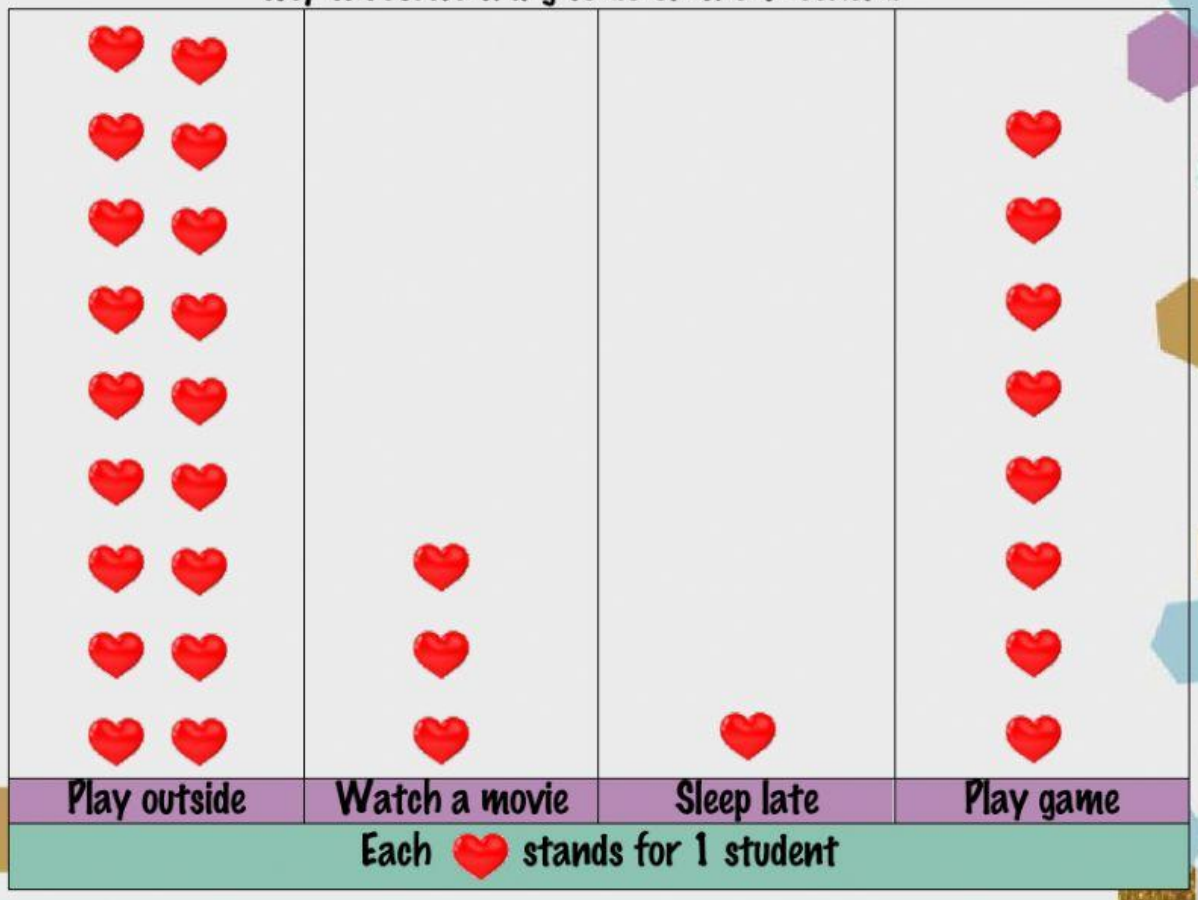

The table below show the result of Year 1 students voted for their favourite thing to do on the Weekend.

My favourite thing to do on the Weekend

Read the data on pictograms and answer the questions below.

Favourite thing to do on the Weekend	Number of students
Play outside	
Watch a movie	
Sleep late	
Play game	

LIVEWORKSHEETS

More Pictograms Activity 3

SCHOLASTIC
Let's Find Out
My Weekly Reader

Graphing

My name _____

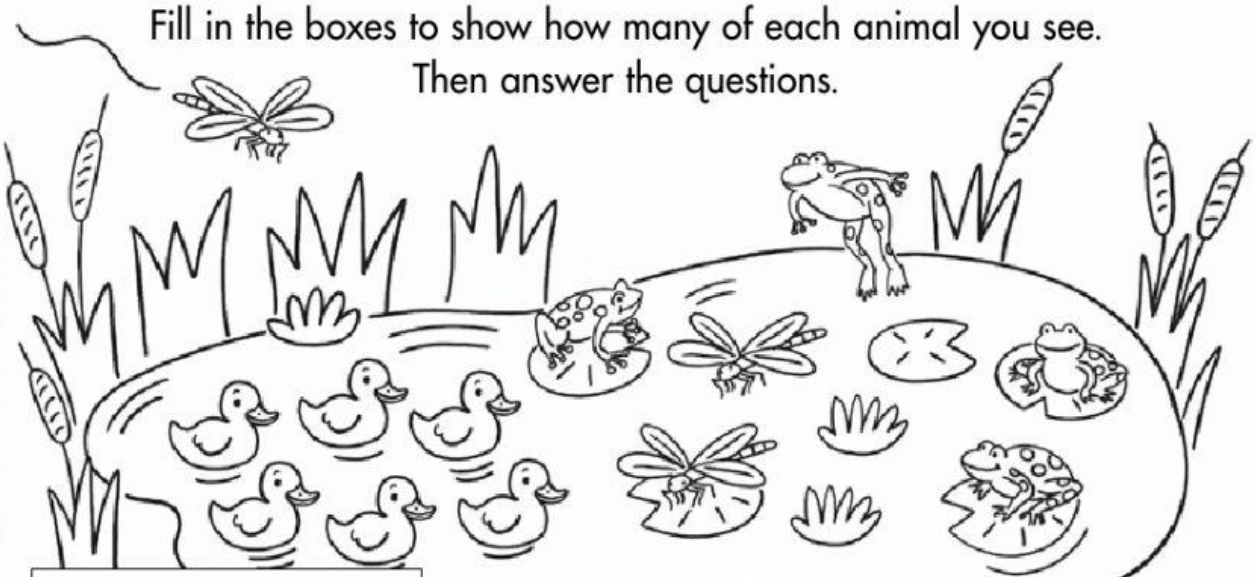

Graph the Pond Animals

Fill in the boxes to show how many of each animal you see.

Then answer the questions.

key: Each ✓ stands for 1 animal

Pond Animal Graph

Type of Animal	1	2	3	4	5	6
frog						
duckling						
dragonfly						

Number of Each Animal

1. How many 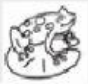 are at the pond? _____

2. How many 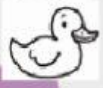 are at the pond? _____

Bonus: How many animals are at the pond altogether? _____

TEACHER: SCHOLASTIC INC. GRANTS YOU PERMISSION TO REPRODUCE THIS PAGE © 2018 BY SCHOLASTIC INC.

ILLUSTRATIONS: JULISSA MORA

LIVEWORKSHEETS