Name: _____ KG 3/ _____

Write whether the numbers are odd or even.

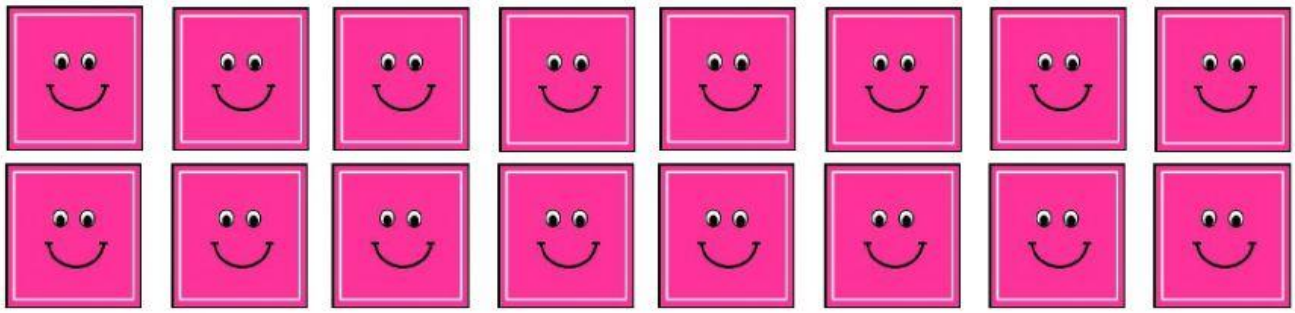

Sixteen is an _____number.

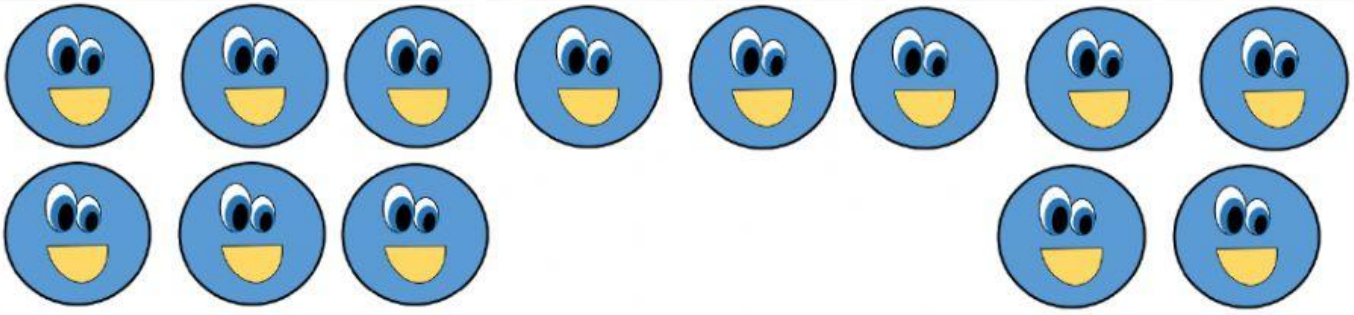

Thirteen is an _____number.

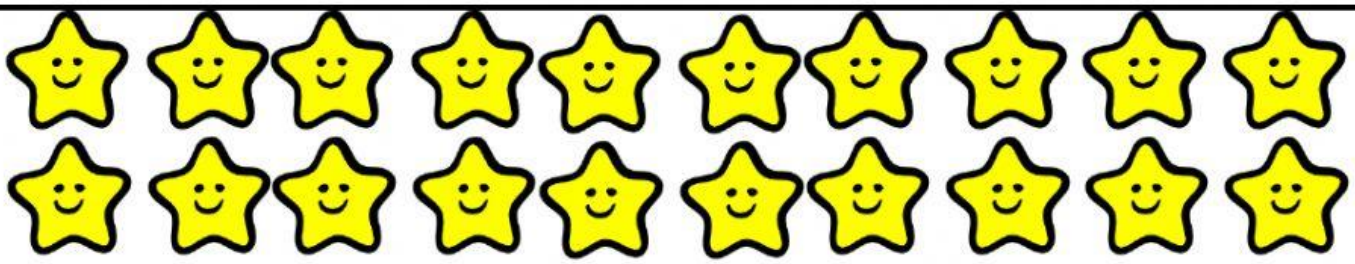

Twenty is an _____number.

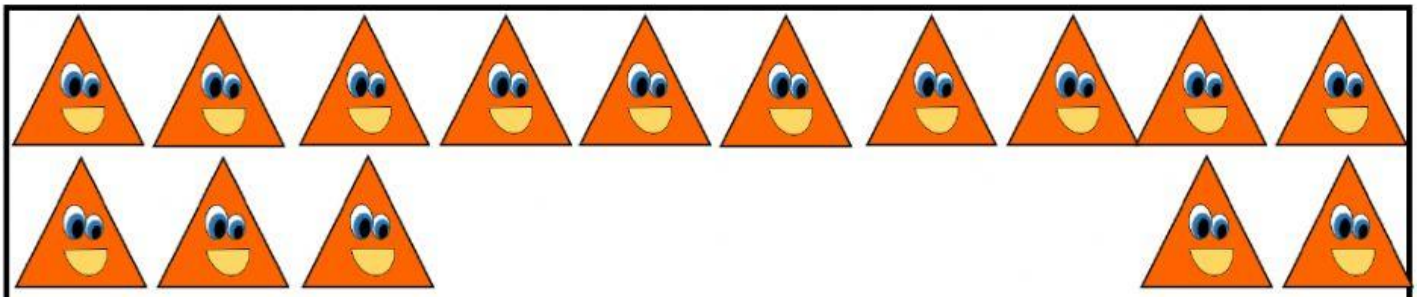

Fifteen is an _____number.

LIVEWORKSHEETS