Counting Coins and Bills

1. Which set has 14 coins?

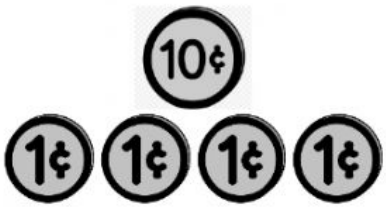

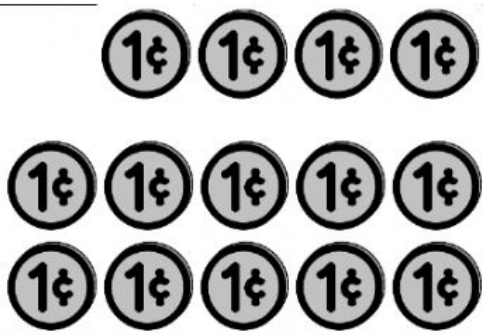

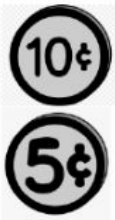

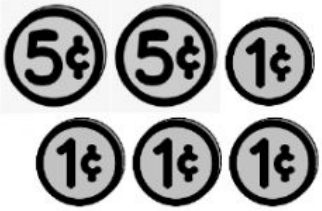

2. Which set has 14 dollars ?

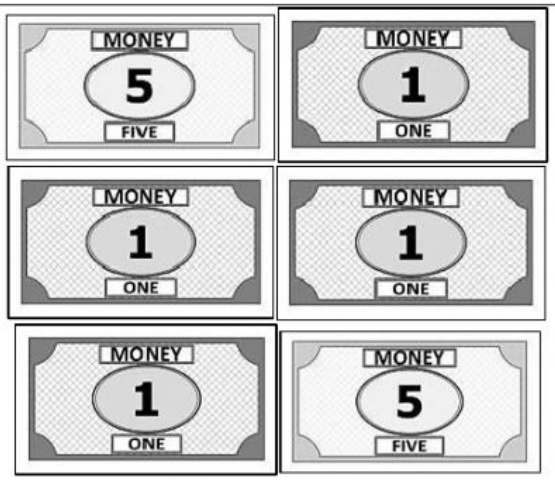

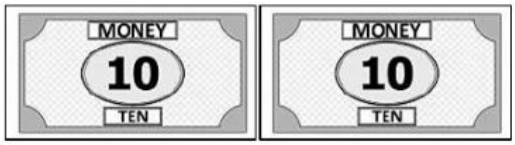

LIVEWORKSHEETS