INDIAN LANGUAGE SCHOOL

GRADE – II **MATHEMATICS LIVE WORKSHEET**

2D and 3D SHAPES

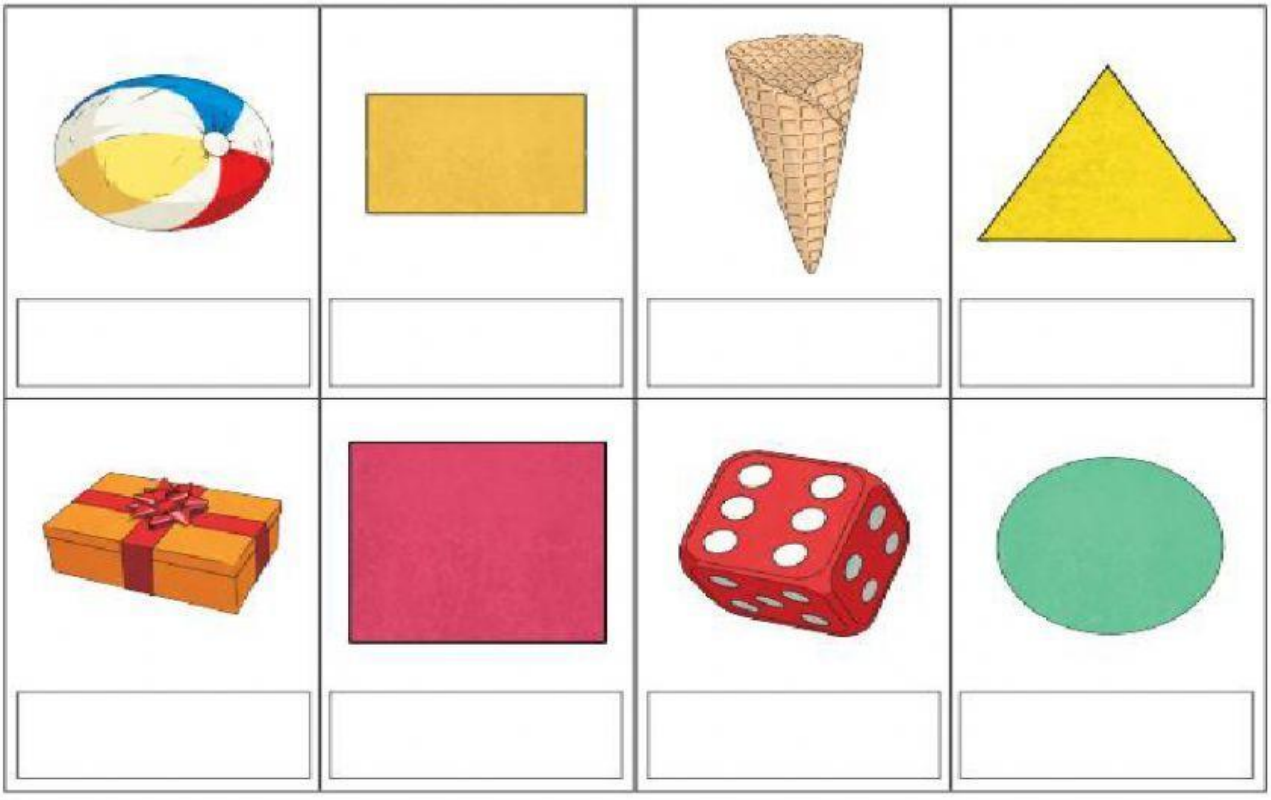

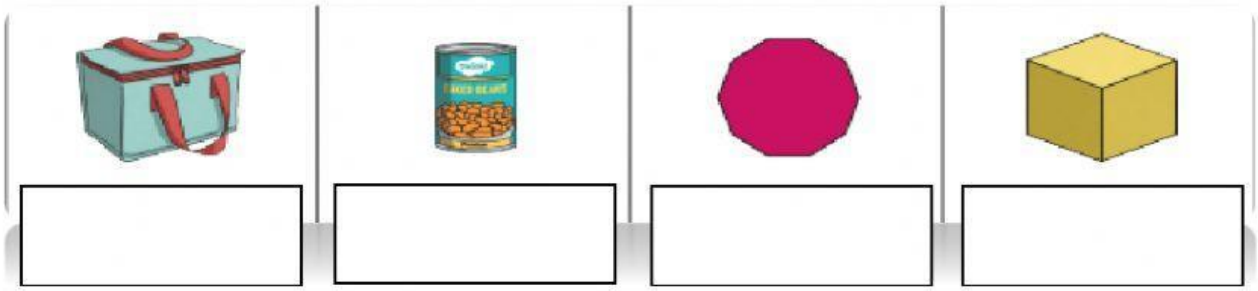

With the help of the word bank given below, drag the correct name of each 2D and 3D shape in the correct box.

sphere	cone	cuboid	square
cube	triangle	rectangle	circle
cuboid	cylinder	decagon	cube

LIVEWORKSHEETS