1-

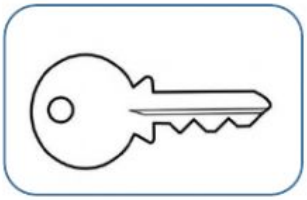

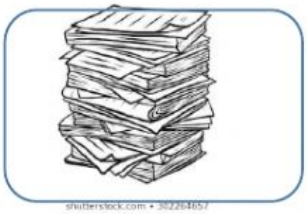

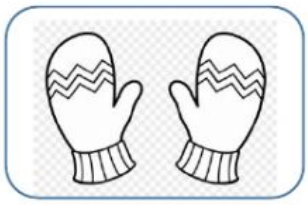

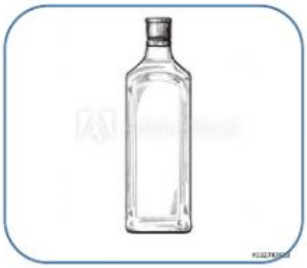

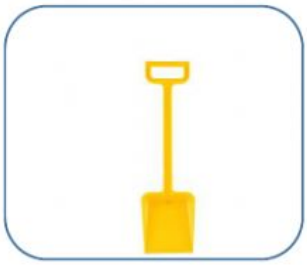

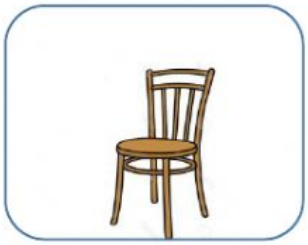

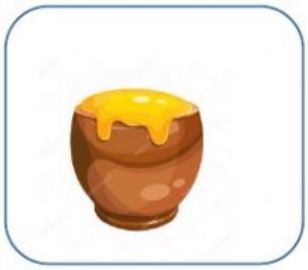

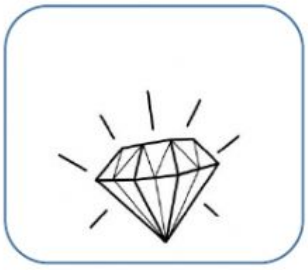

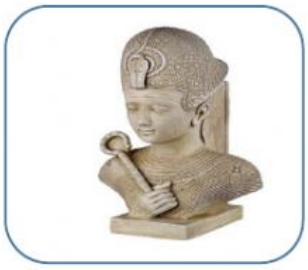

What materials are these objects made of? **Match.** Are each of these objects made from natural or man-made materials? **Chose the correct answer.**

NATURAL/MANMADE

PAPER

NATURAL/MANMADE

WOOL

NATURAL/MANMADE

METAL

NATURAL/MANMADE

PLASTIC

NATURAL/MANMADE

WOOD

NATURAL/MANMADE

GLASS

NATURAL/MANMADE

STONE

NATURAL/MANMADE

CLAY

NATURAL/MANMADE

DIAMOND

LIVEWORKSHEETS

2- States of matter: Write **solid, liquid or gas** in the correct places.

1

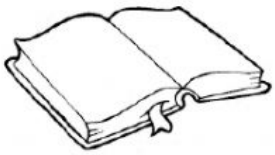

2

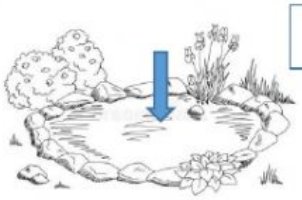

3

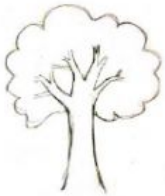

4

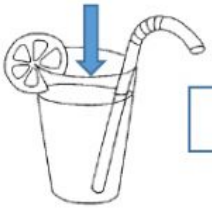

5

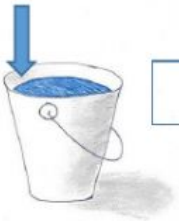

6

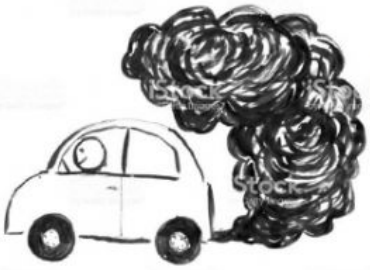

7

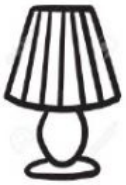

8

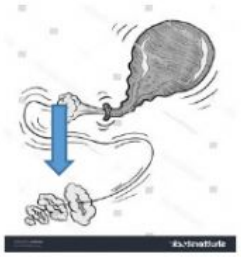

LIVEWORKSHEETS

3-

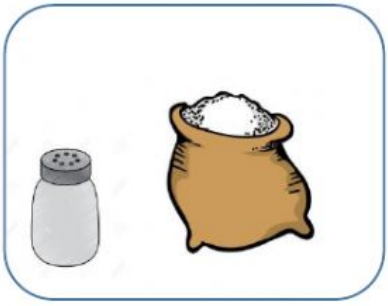

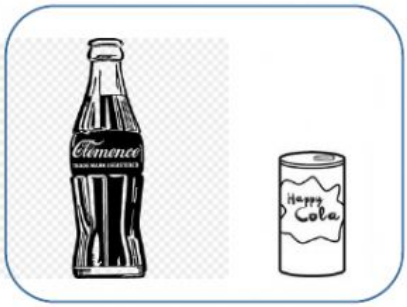

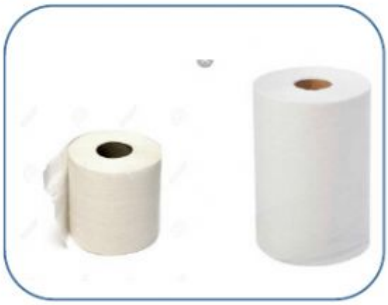

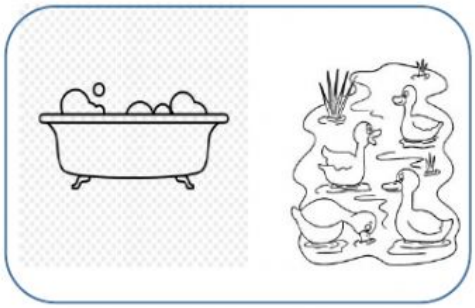

Mass and volume. Chose the object that holds more volume in each pair.

4-

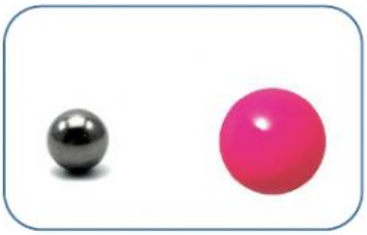

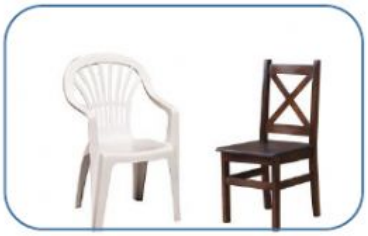

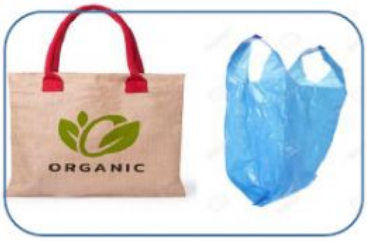

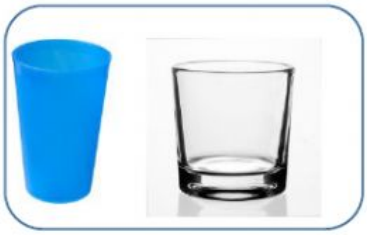

Mass and volume. Chose the object with more mass in each pair

LIVEWORKSHEETS

LIVEWORKSHEETS