ACADEMICS REDEFINED MODEL INDIAN SCHOOL

Naughty NEWTONS

Name:_____

SuperK-Foundation
Math

1. Find which group has more:

a.

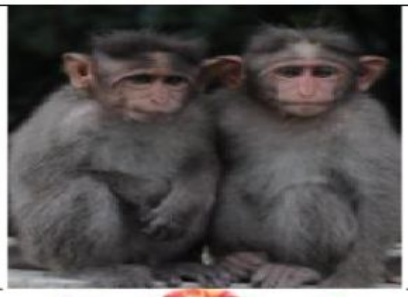

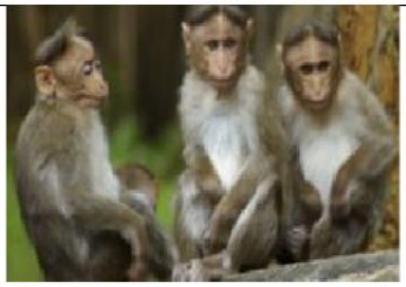

b.

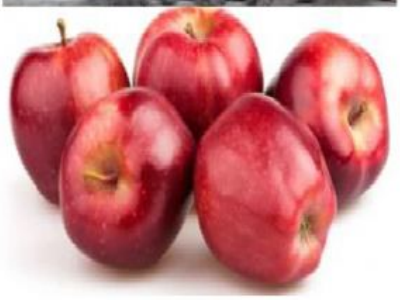

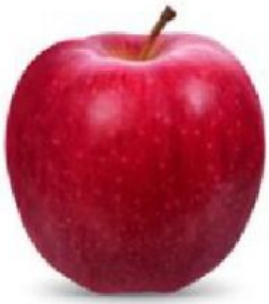

2.Find which group has less:

a.

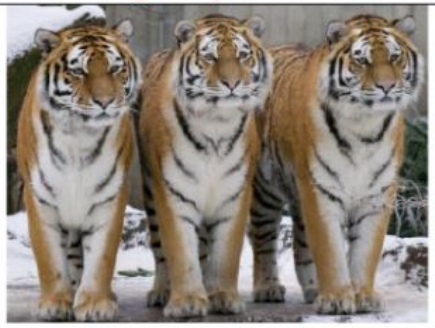

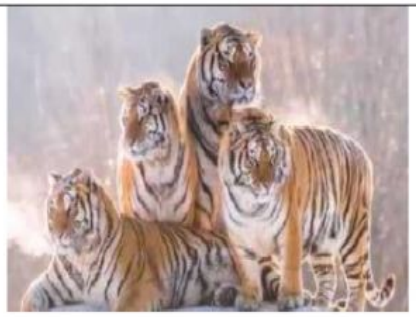

b.

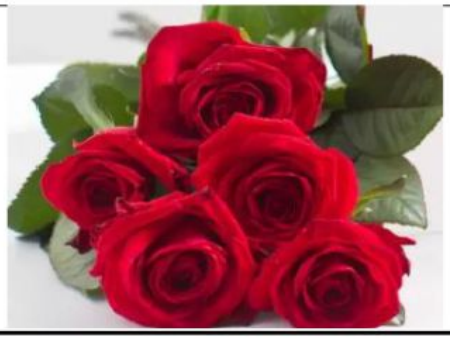

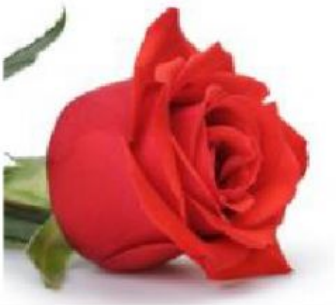

LIVEWORKSHEETS