Addition Matching

Match each group of pictures on the left to the correct equation on the right.

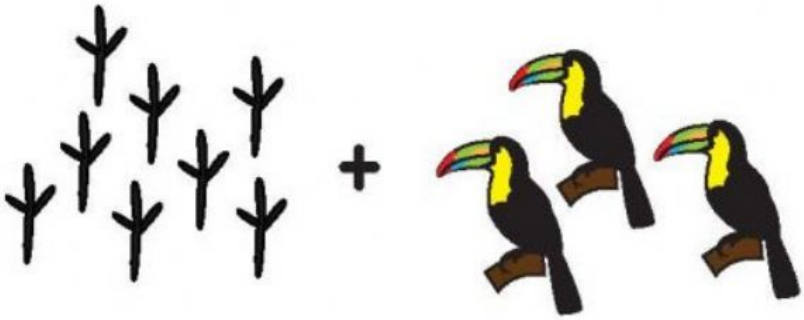

2+8

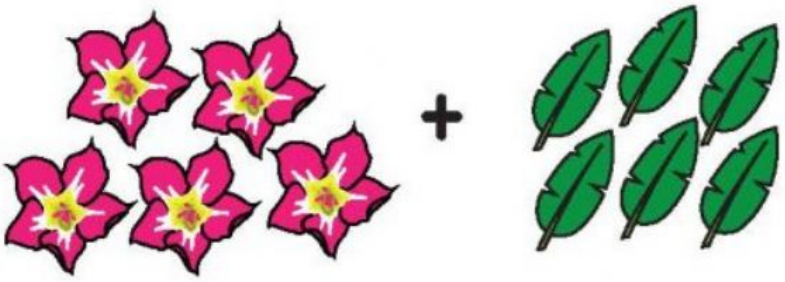

8+3

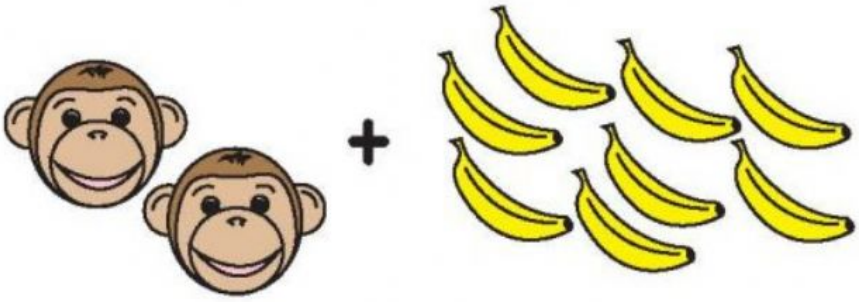

7+4

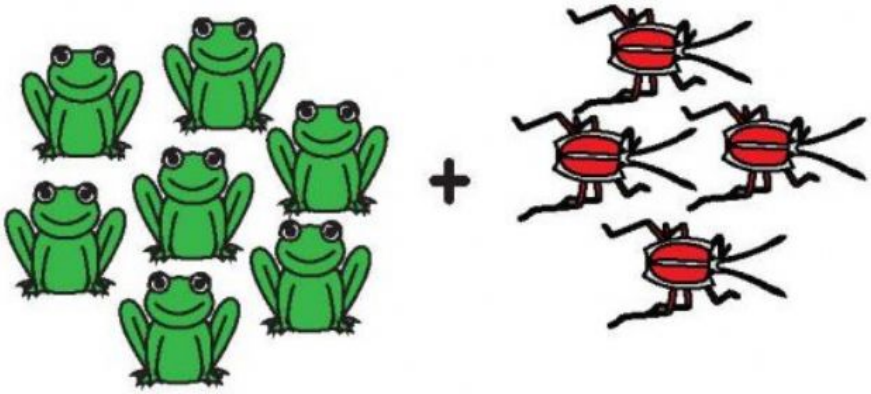

5+6

LIVEWORKSHEETS