1 How much does each object weigh?

a)

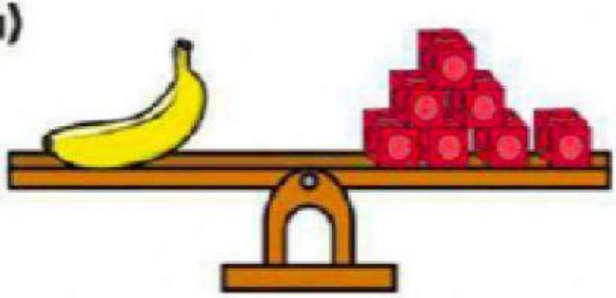

The banana weighs _____ cubes.

b)

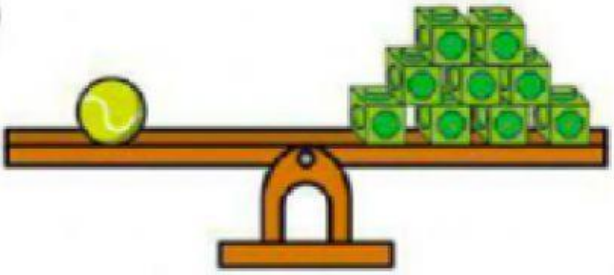

The tennis ball weighs _____ cubes.

c)

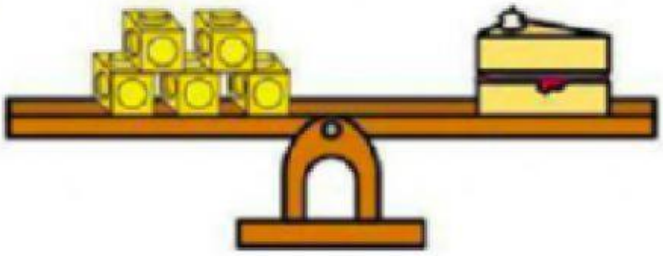

The slice of cake weighs _____ cubes.

LIVEWORKSHEETS

How Much does it Weigh?

Look at each balancing scale and measure how much each object weighs. Write your answer on the line.

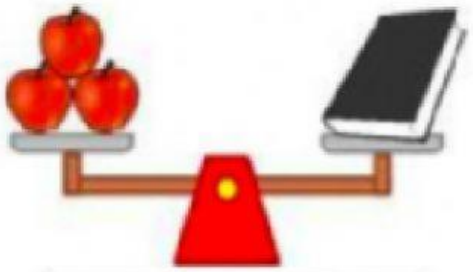

The weight of the book in apples is _____.

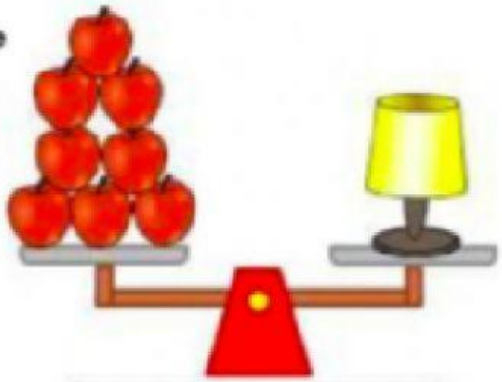

The weight of the table lamp in apples is _____.

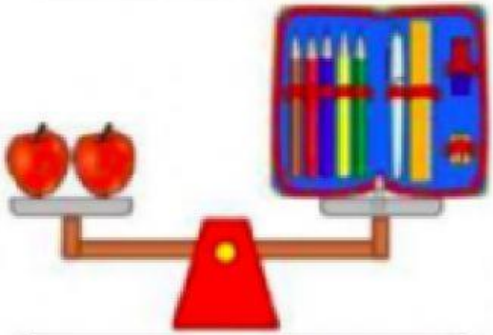

The weight of the pencil case in apples is _____.

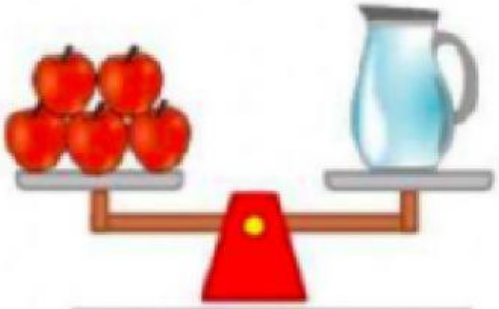

The weight of the pitcher in apples is _____.

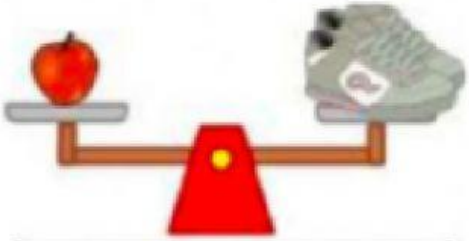

The weight of the trainers in apples is _____

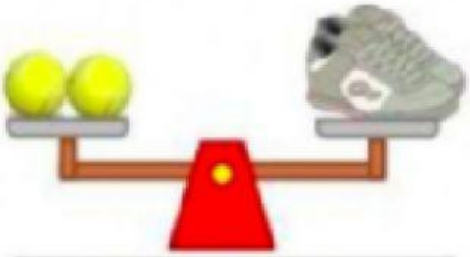

The weight of the trainers in tennis balls is _____.

Which object is the heaviest? _____

LIVEWORKSHEETS