ARMI ACADEMICS REDEFINED MODEL INDIAN SCHOOL Naughty NEWTONS	**Surprise Test1** **SKF**	**Date:_____** **Sub: Math** **Name:_____**

1	**Select the group which has fewer number of objects**
a.	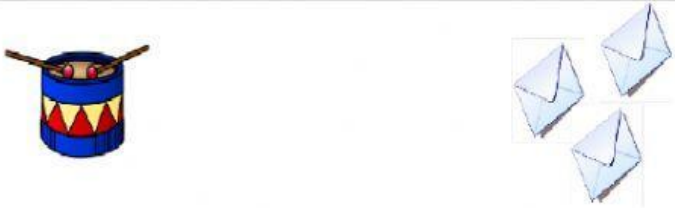
b.	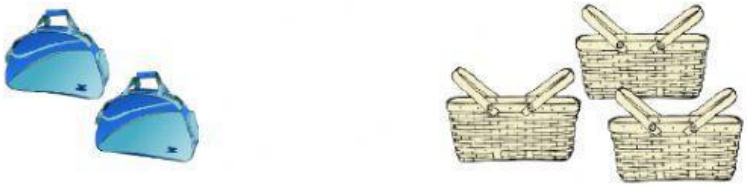
2	**Select the group which has more number of objects**
a.	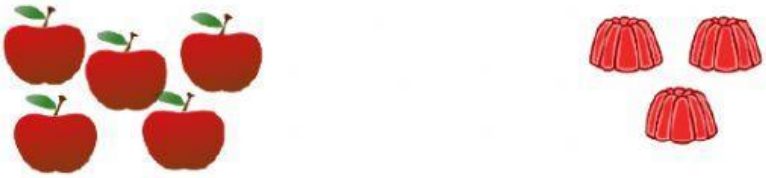
b.	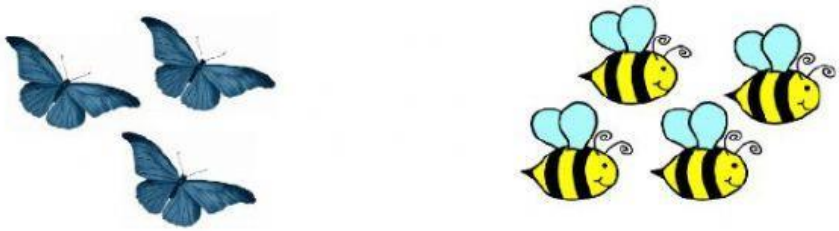
3.	Select the groups which are equals
a.	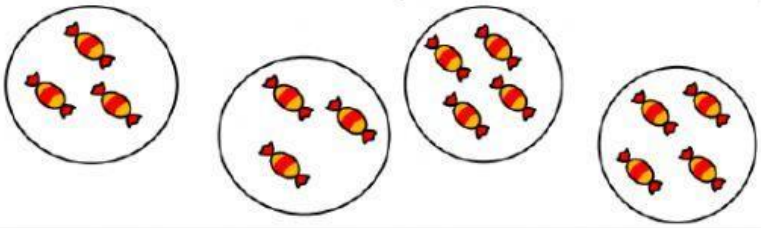

LIVEWORKSHEETS

ARMI ACADEMICS REDEFINED MODEL INDIAN SCHOOL Naughty NEWTONS	**Surprise Test1** **SKF**	**Date:_____** **Sub: Math** **Name:_____**

4.	Select the groups which are unequals
a.	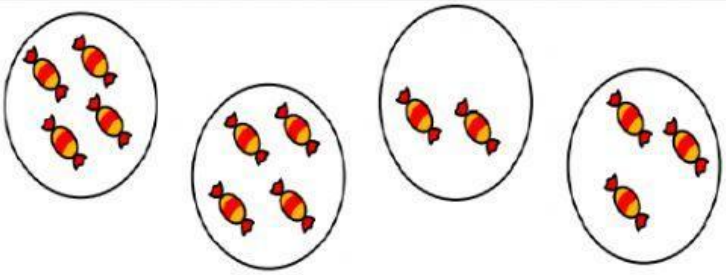
5.	Tick the set that are equal
a.	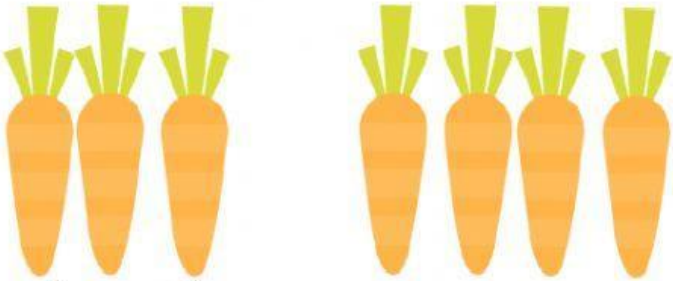
b.	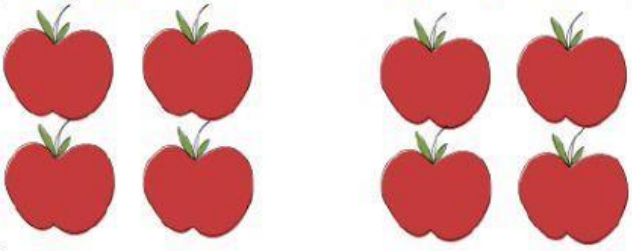
c.	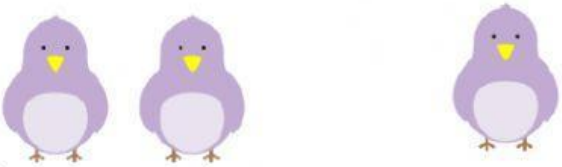
d.	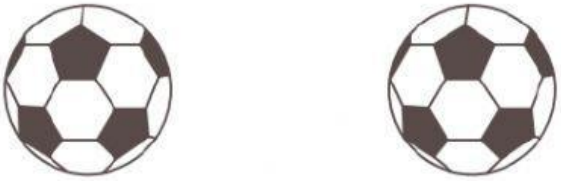

LIVEWORKSHEETS