Name:_____Grade &Section:_____

Directions. Write in words the value of the coin given in each number.

1. 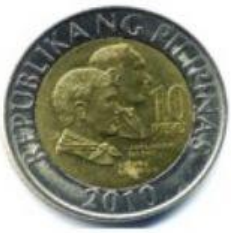

_____

2. 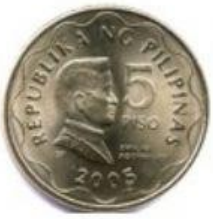

_____

3. 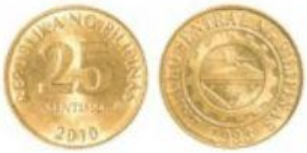

_____

4. 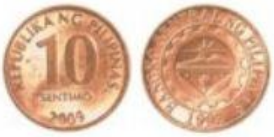

_____

5. 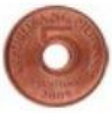

_____

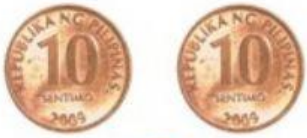

6. 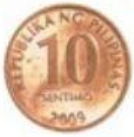

_____

7. 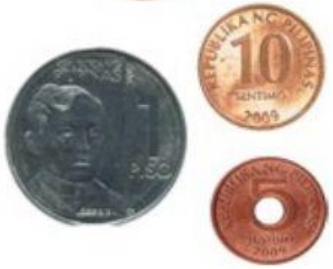

_____

LIVEWORKSHEETS