Name:_____ Date:_____

1.

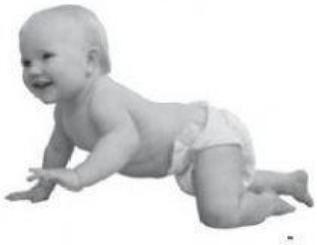

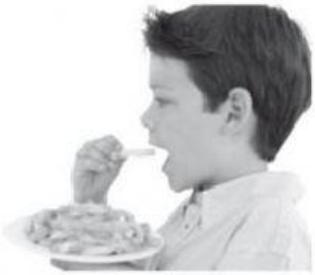

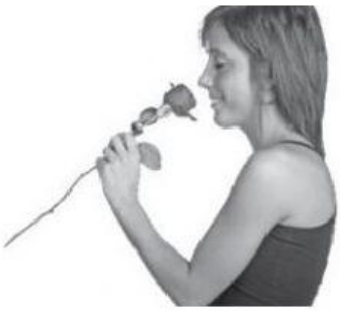

Write the correct life process:

2.

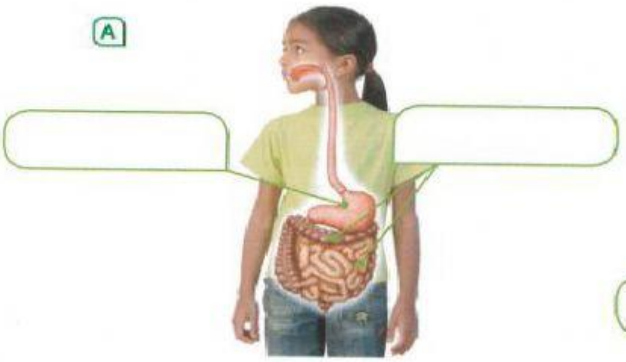

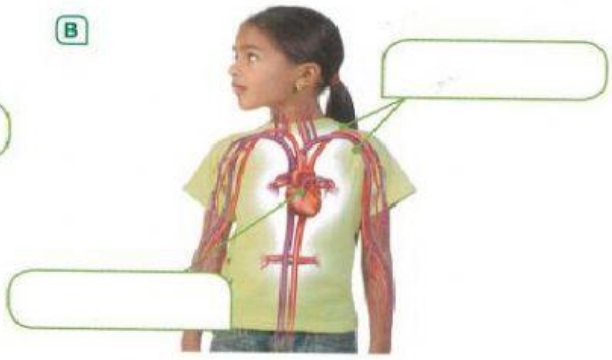

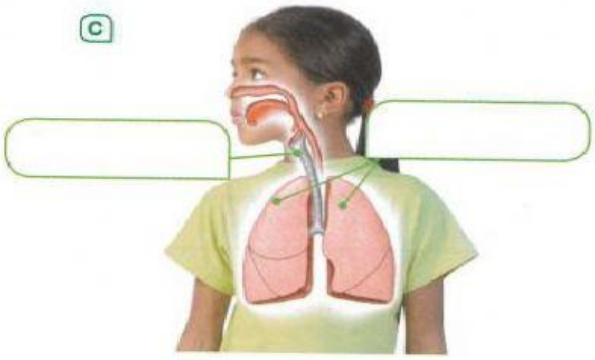

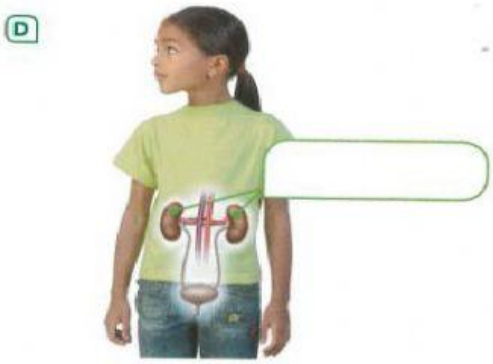

Label the organs

LIVEWORKSHEETS

3.

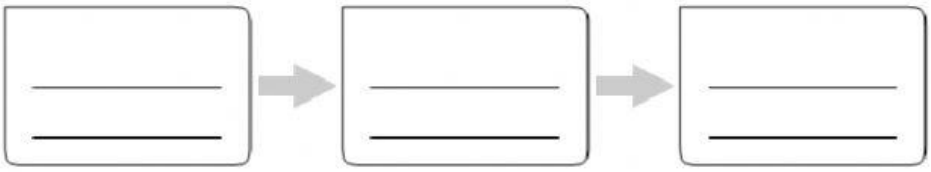

Put the words in order to complete the diagram

locomotor system – sense organs – nervous system

- Sensitivity is a constant process. It involves different systems and organs in the body:

4.

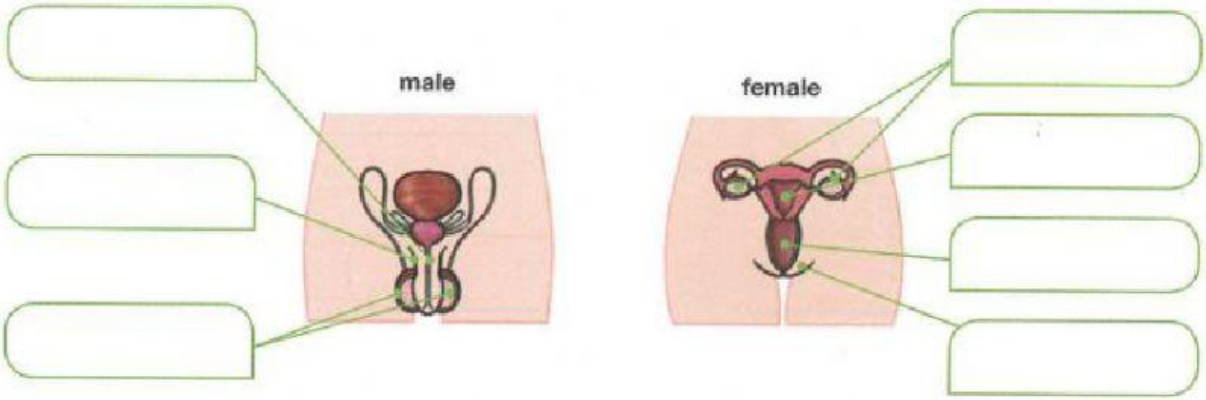

Label the reproductive organs.

LIVEWORKSHEETS