Attraction and Repulsion Worksheet

a) Are the arrangements of the magnets below like poles or unlike poles? Choose the answer from the drop-down option.

1. 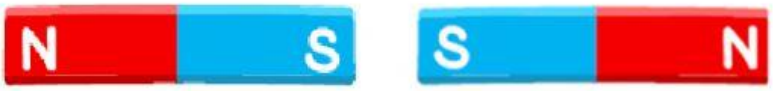	
2. 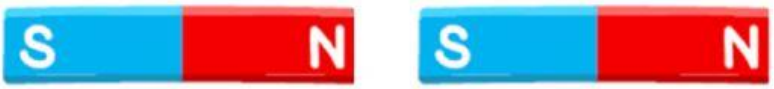	
3. 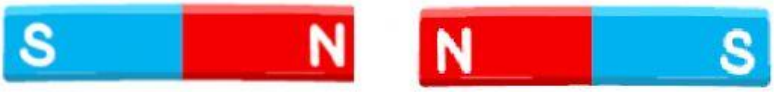	
4. 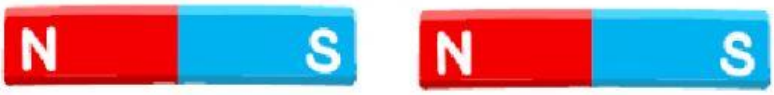	

b) What will happen if the magnets below are brought together. Choose the answer from the drop-down option.

5.. 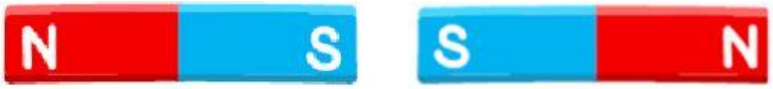	
6. 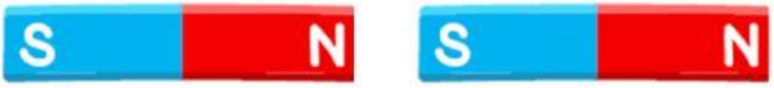	
7. 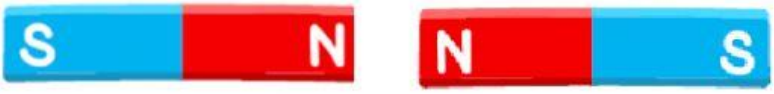	
8. 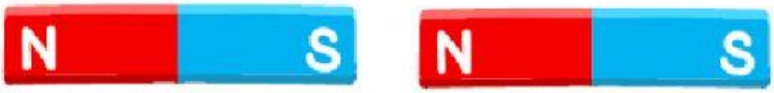	

c) Which force does a repulsion use, is it a pull or push force?

d) Which force does an attraction use, is it a pull or push force?

LIVEWORKSHEETS