Fill in the blanks and find out the total.

1

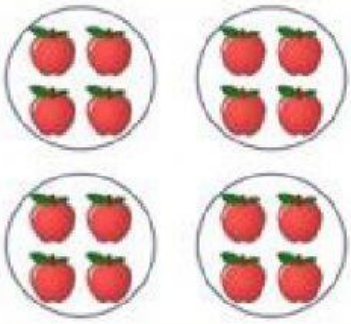

____ groups of ____ apples each.

= ____ + ____ + ____ + ____

= ____ × ____

= _____

2

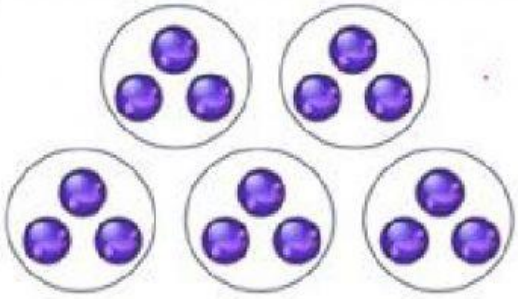

____ groups of ____ marbles each.

= ____ + ____ + ____ + ____ + ____

= ____ × ____

= _____

3

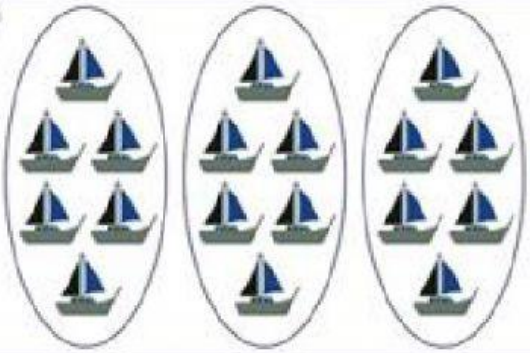

____ groups of ____ boats each.

= ____ + ____ + ____

= ____ × ____

= _____

LIVEWORKSHEETS