Name: _____

Mathematics – Bar Graph

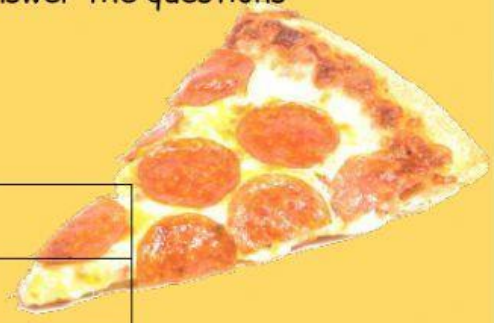

Instructions: Study the information on the graph and answer the questions that follow.

Favourite Food

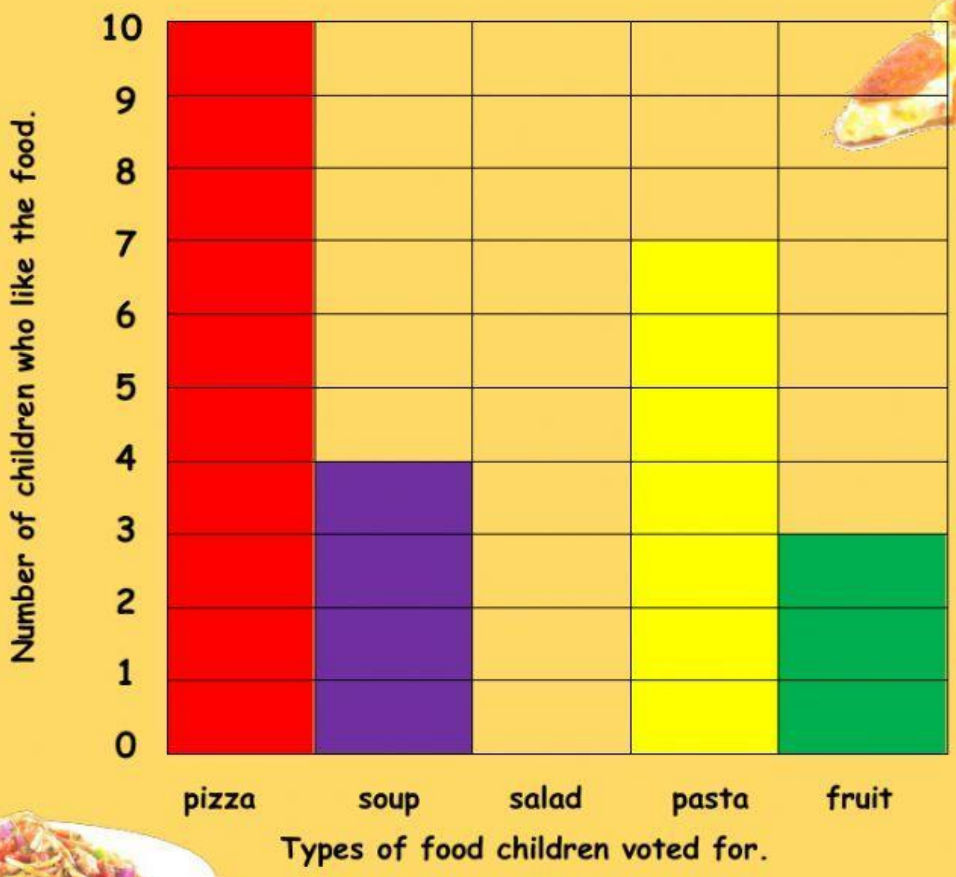

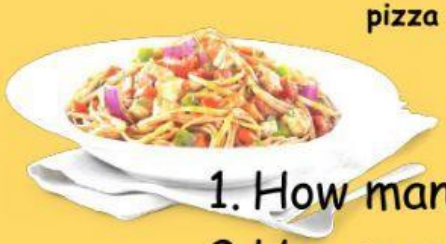

1. How many children like pizza? _____
2. How many children like fruit? _____
3. Which food is liked the least? _____
4. Which food do 7 children like? _____
5. How many more children like pizza than soup?

_____

LIVEWORKSHEETS