Activity 2

Write the time according to the activities given.

Time	Quarter past seven	Half past ten	Three o'clock	Quarter past five
Activity	Doing exercise	Swimming	Studying	Playing football

a

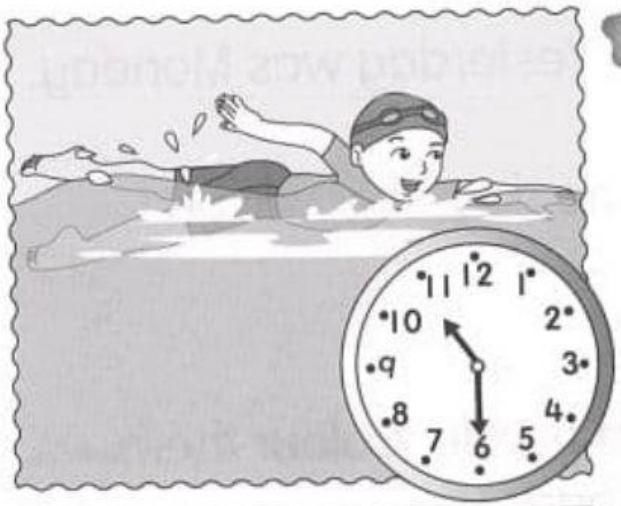

b

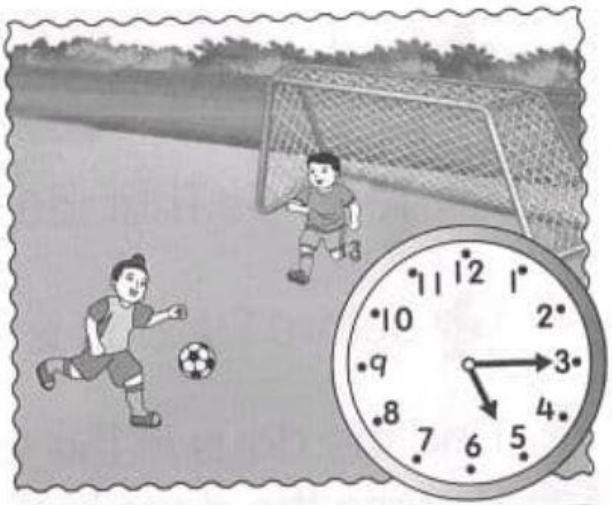

c

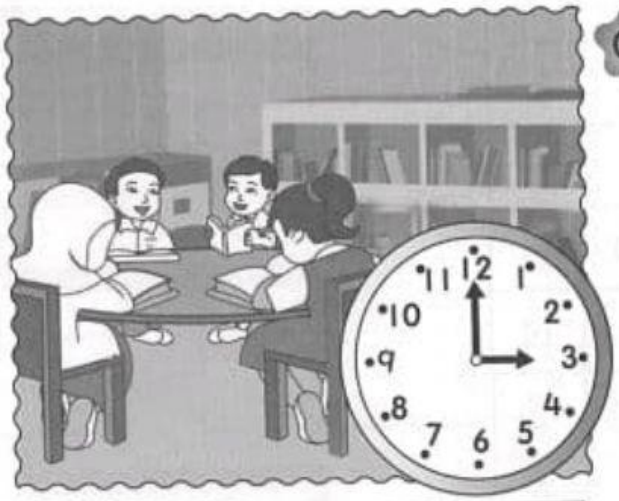

d

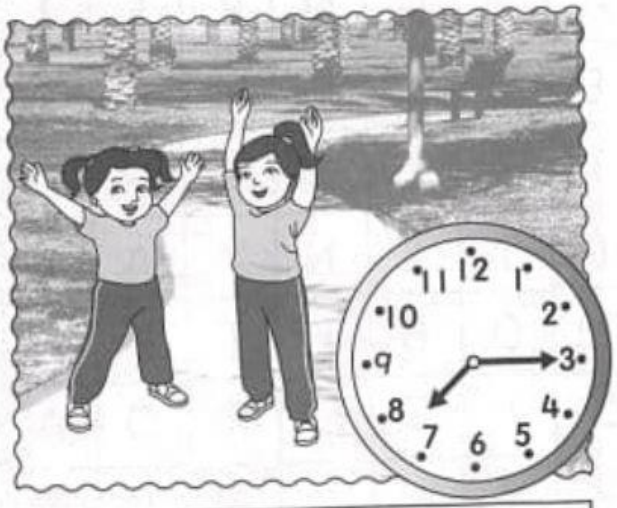

LIVEWORKSHEETS