Activity 2

Look at the shaded portion on the clock face.
Fill in the blank.

half an hour

quarter of an hour

three quarters of an hour

a

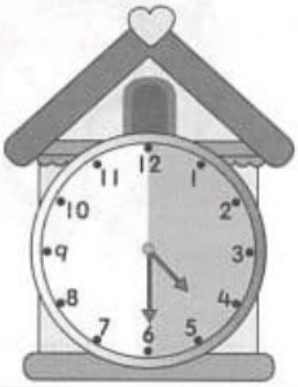

b

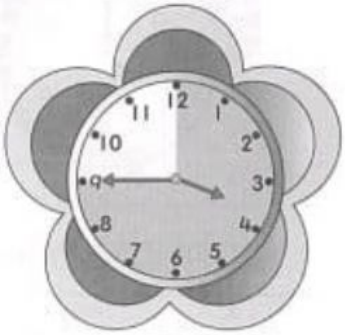

c

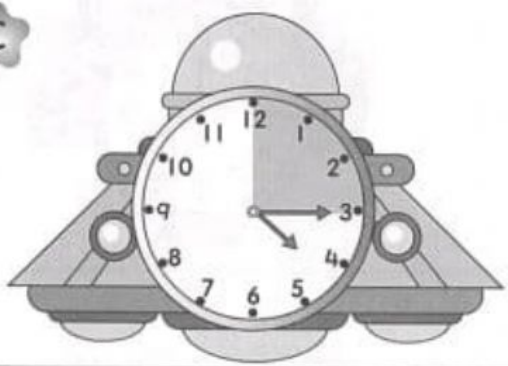

d

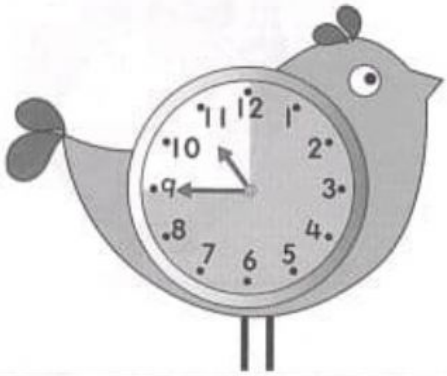

e

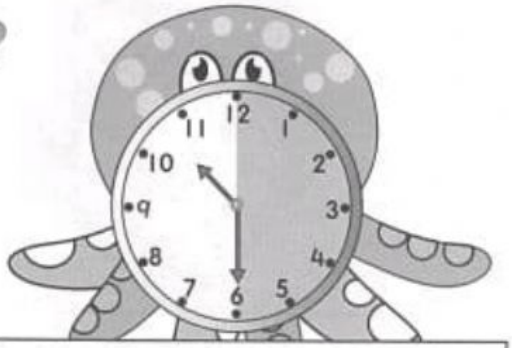

f

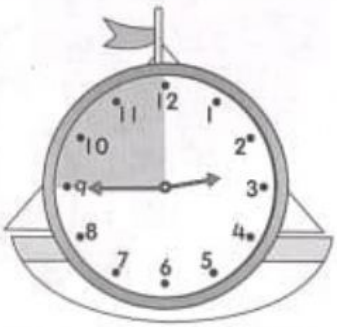

LIVEWORKSHEETS