Equal to (=)

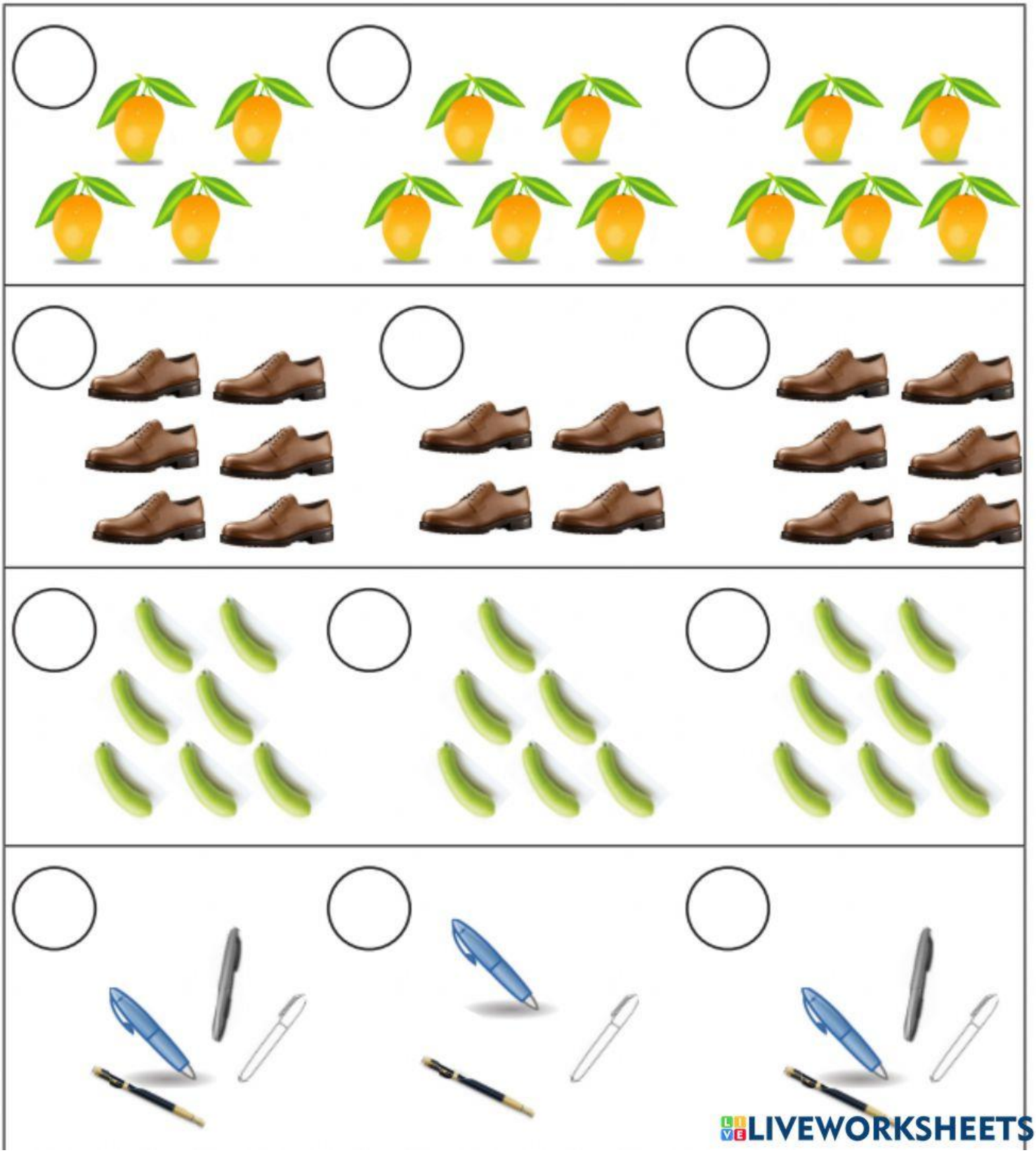

Two out of three sets in each row are equal. Let us count and ✓ sets that are equal

LIVEWORKSHEETS