Number Sense (Homework)

Count the objects to see how many in all. (5 points)

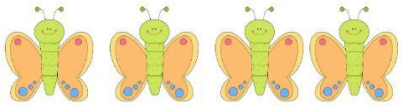

_____

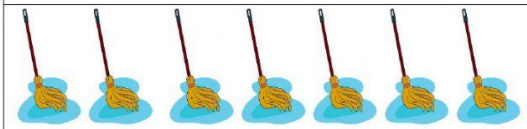

_____

_____

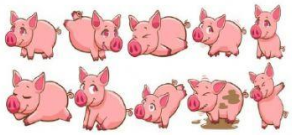

_____

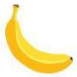

_____

Joining Sets

Join the sets by counting the items in each row altogether, to find the sum. (5 points)

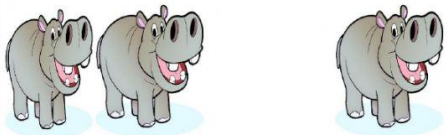

_____

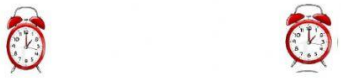

_____

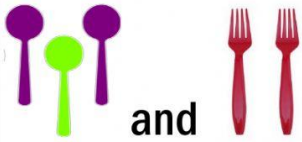

and _____ altogether.

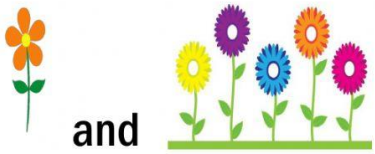

and _____in all.

Dan has 2 cats and 0 dogs. How many pets does he have in all? _____

LIVEWORKSHEETS