Lindopark Primary: Mathematics: Grade 3 Term 2: Week 4: Wednesday

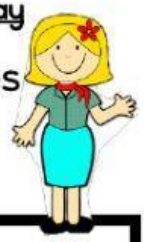

Write the repeated addition and multiplication sentences that illustrates each picture.

The first one has been done for you

1.	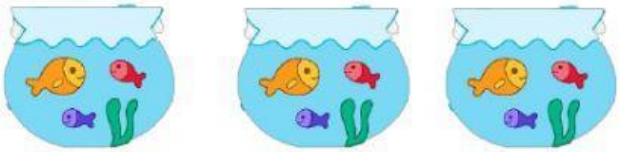	3 + 3 + 3 = 9 3 X 3 = 9
2.	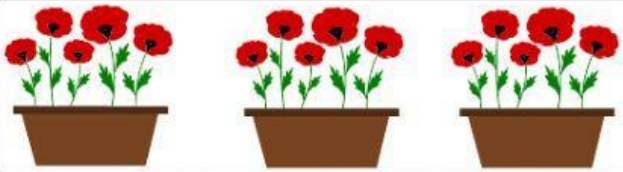	
3.	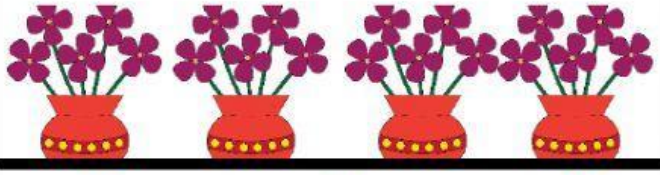	
4.	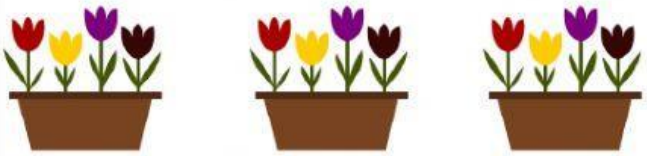	
5.	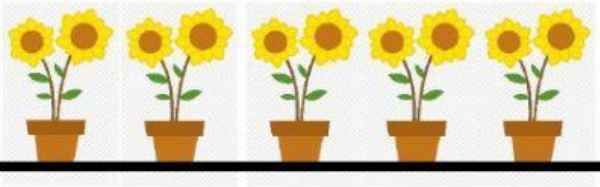	
6.	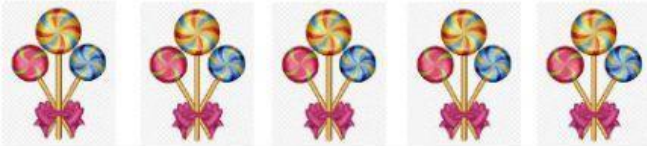	
7.	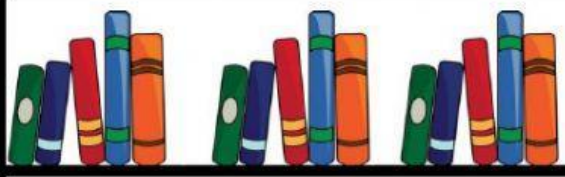	
8.	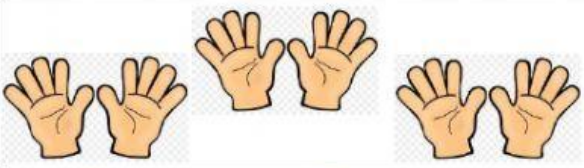	
9.	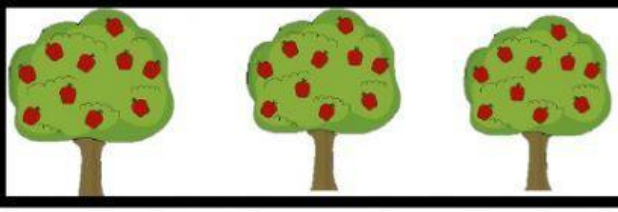	

LIVEWORKSHEETS