# Injective, Surjective, and Bijective Functions

**Mathematics | Multiclass 10-11 | Semester 2 | Term 3**

Friday, January 22, 2021

---

**Determine whether the function represented by the allow diagram is injective, surjective, or bijective and write down your reason!**

| | | |
|---|---|---|
| 1 | 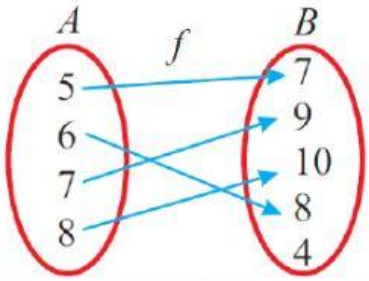 | |
| 2 | 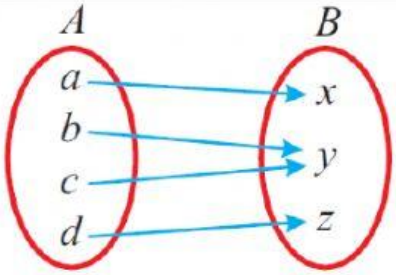 | |
| 3 | 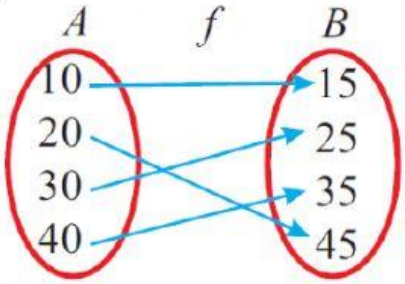 | |
| 5 | 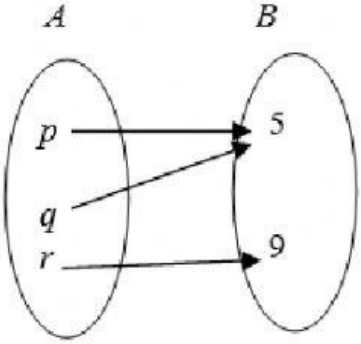 | |

| | | | |
|---|---|---|---|
| 6 | 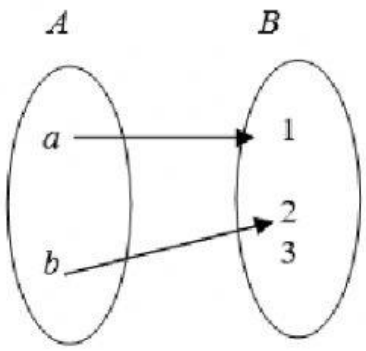 A<br>B<br>a<br>b<br>1<br>2<br>3 | | |
| 7 | 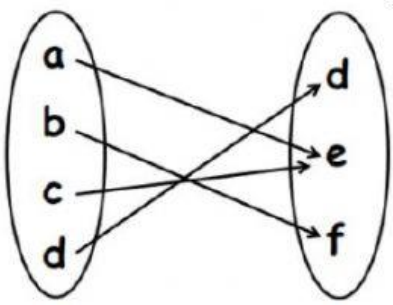 a<br>b<br>c<br>d<br>d<br>e<br>f | | |
| 8 | 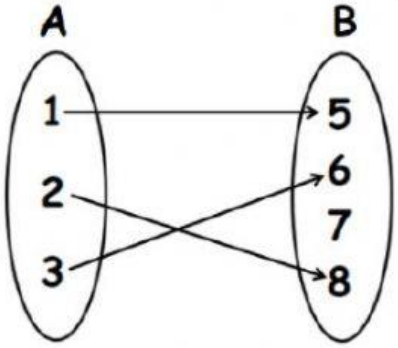 A<br>B<br>1<br>2<br>3<br>5<br>6<br>7<br>8 | | |
| 9 | 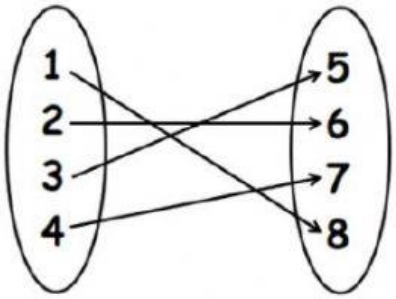 1<br>2<br>3<br>4<br>5<br>6<br>7<br>8 | | |

| | | |
|---|---|---|
| 10 | 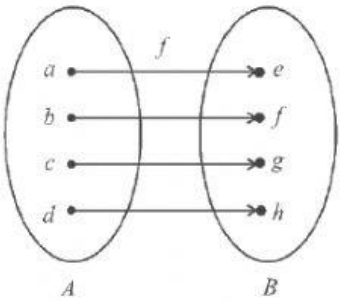 | |