Mathematics (3 & 4 Years)

Topic: Less and More

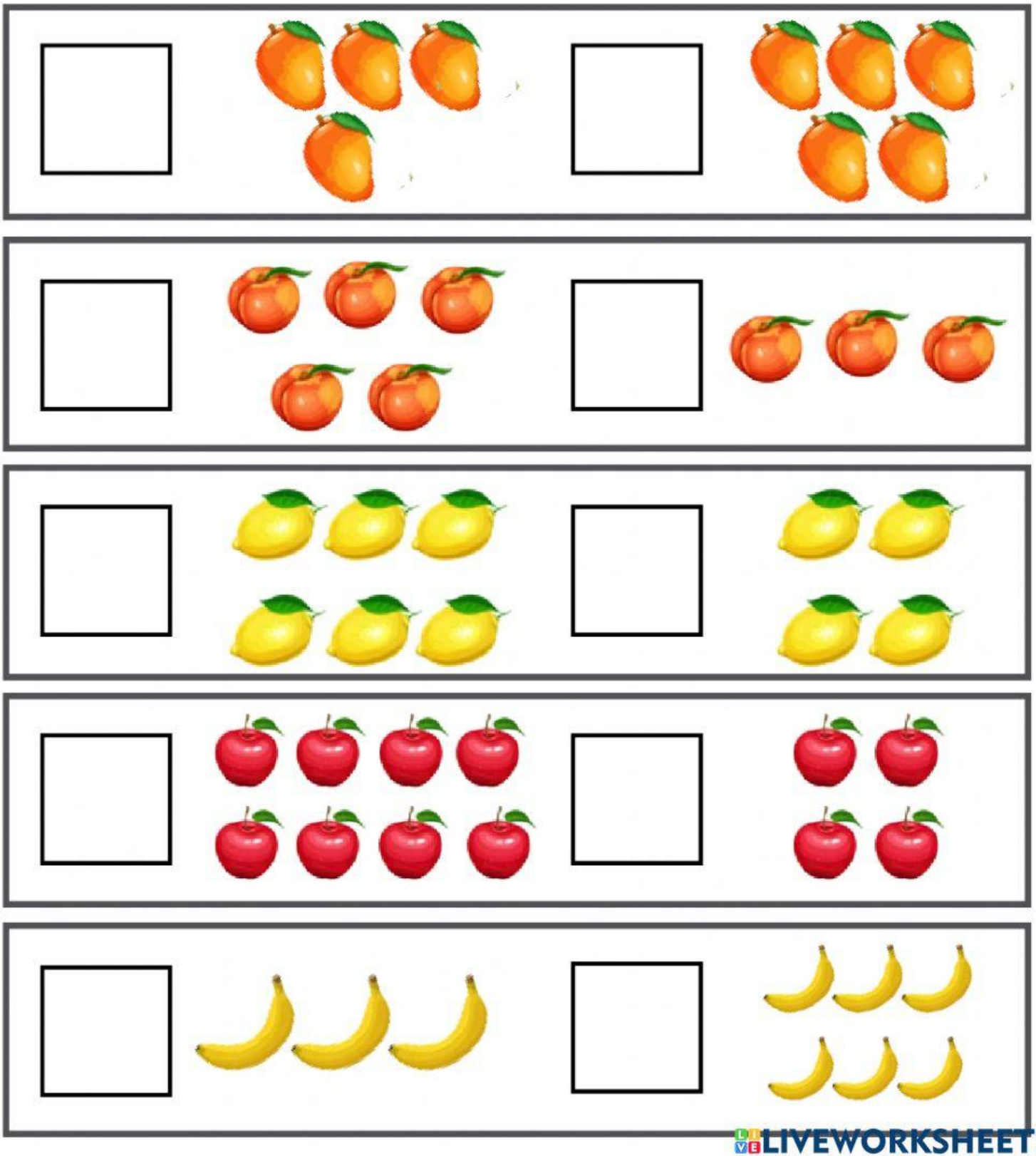

Tick (/) the group which has more number of objects.

LIVEWORKSHEETS