Nama: Tarikh:

Operasi Tambah

Lengkapkan operasi tambah berikut.

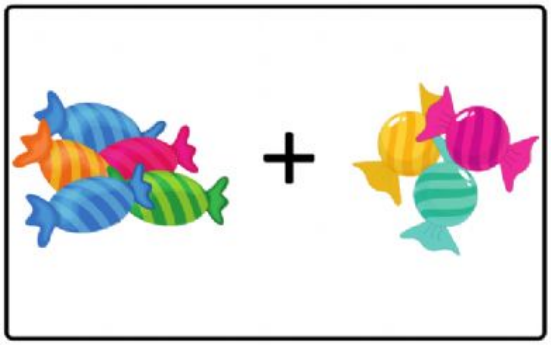

☐ + ☐ = ☐

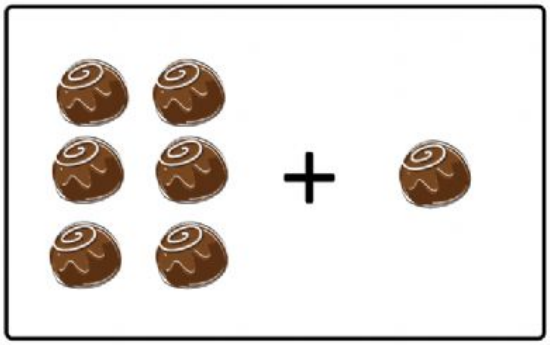

☐ + ☐ = ☐

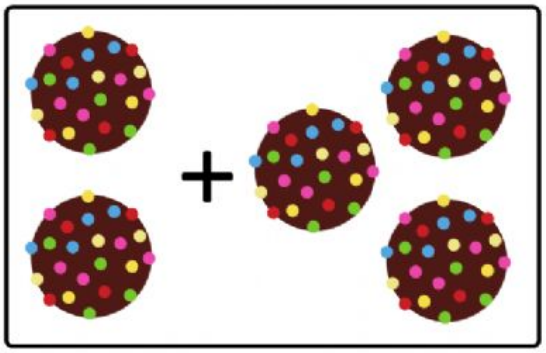

☐ + ☐ = ☐

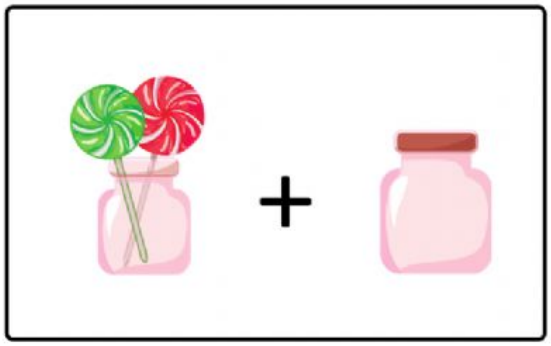

☐ + ☐ = ☐

LIVEWORKSHEETS