D.A.V. PUBLIC SCHOOL,PRATAP VIHAR

CLASS-FIRST

Mathematics

TOPIC –PLANE SHAPES

Name: _____ Date:_____

Revision:

Plane Shapes- are flat or 2-dimensional shapes.

INSTRUCTION: Complete the table below.

Shape	Name of Shape	No. of Sides	No. of Corners
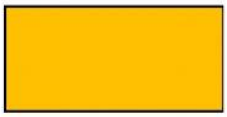	_____	_____	_____
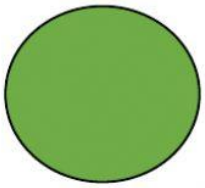	_____	_____	_____
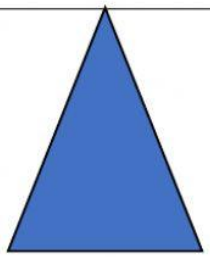	_____	_____	_____
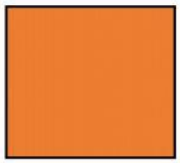	_____	_____	_____

LIVEWORKSHEETS