Name: _____

The shoot system- flowers

1.

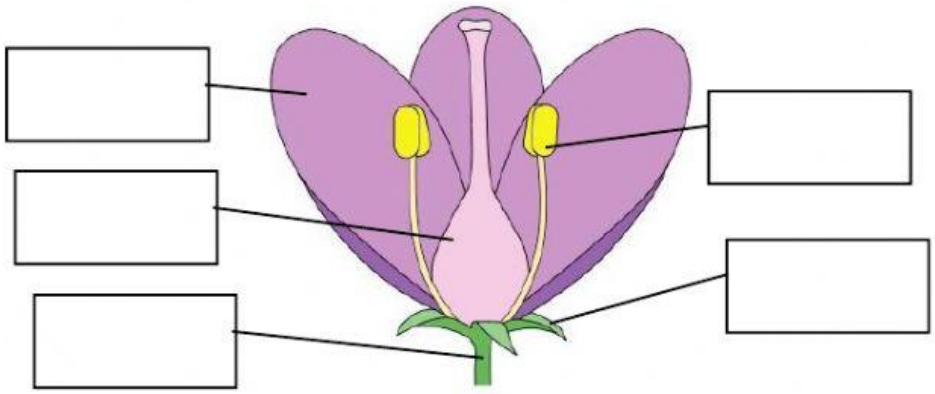

Label the parts of a flower.

2. What is the name of the female part of the flower? _____

3. What is the name of the male part of the flower? _____

4.

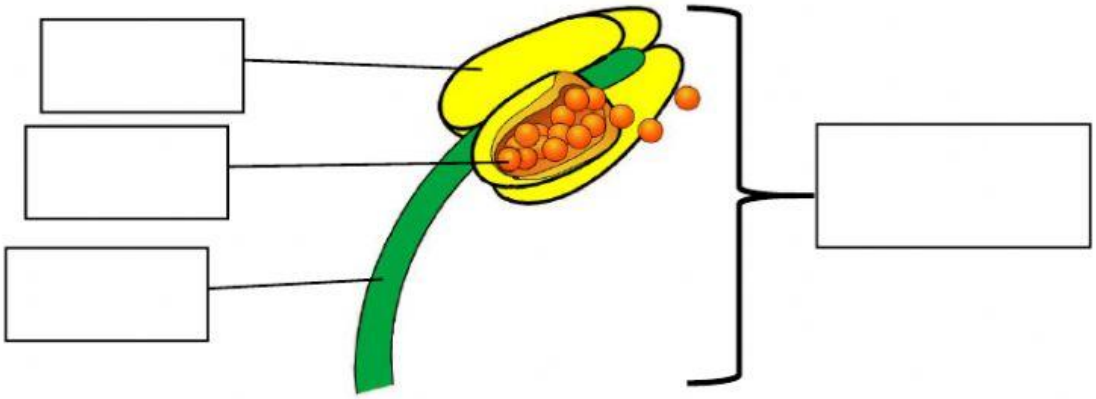

Label the parts of the male part of the flower.

LIVEWORKSHEETS

5.

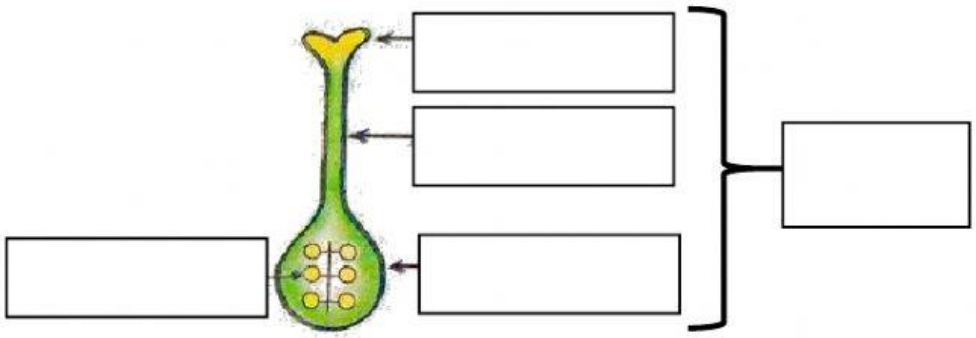

Label the parts of the female part of the flower.

6. Which part of the female part of flower becomes the fruit? _____

7. Which part of the female part of flower becomes the seed? _____

LIVEWORKSHEETS