All about 3D shapes

3D shapes are .....

They are not .....

How much do you know about these shapes?

Complete the table below writing the name of each shape and the number of faces, edges or curved surfaces it has.

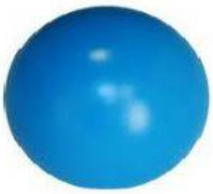	This is a..... It has: .....faces .....points .....curved surface
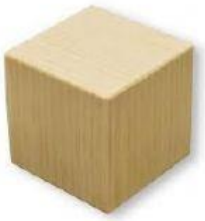	This is a..... It has: .....faces .....points .....curved surface

LIVEWORKSHEETS

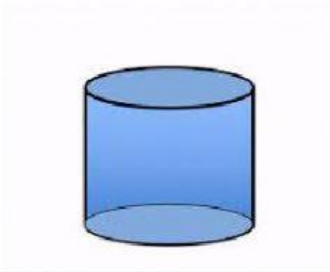	This is a..... It has: .....faces .....points .....curved surface
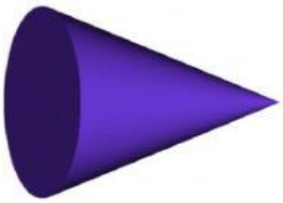	This is a..... It has: .....faces .....points .....curved surface

LIVEWORKSHEETS