






Can you help Maestro complete the rounding off worksheet as part of the space training?





12 spaceships \approx _____



27 stars \approx _____



74 Planets \approx _____



88 Aliens \approx _____