Kendriya Vidyalaya,Kannur

Class:3 **Mathematics** Chapter :Shapes and Designs

How many **edges** and **corners** are there for each shape
Click on the correct answer

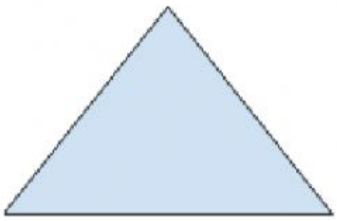	1	2	3
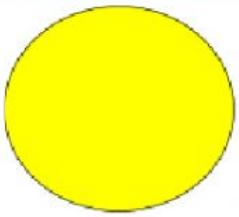	1	2	0
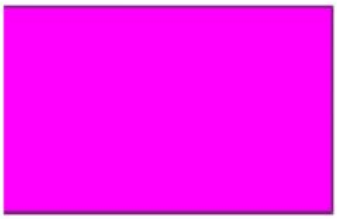	3	4	5
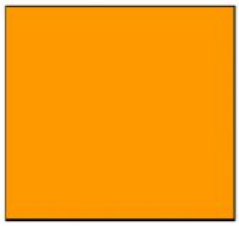	4	5	6

LIVEWORKSHEETS