# TELLING TIME – A QUARTER TO

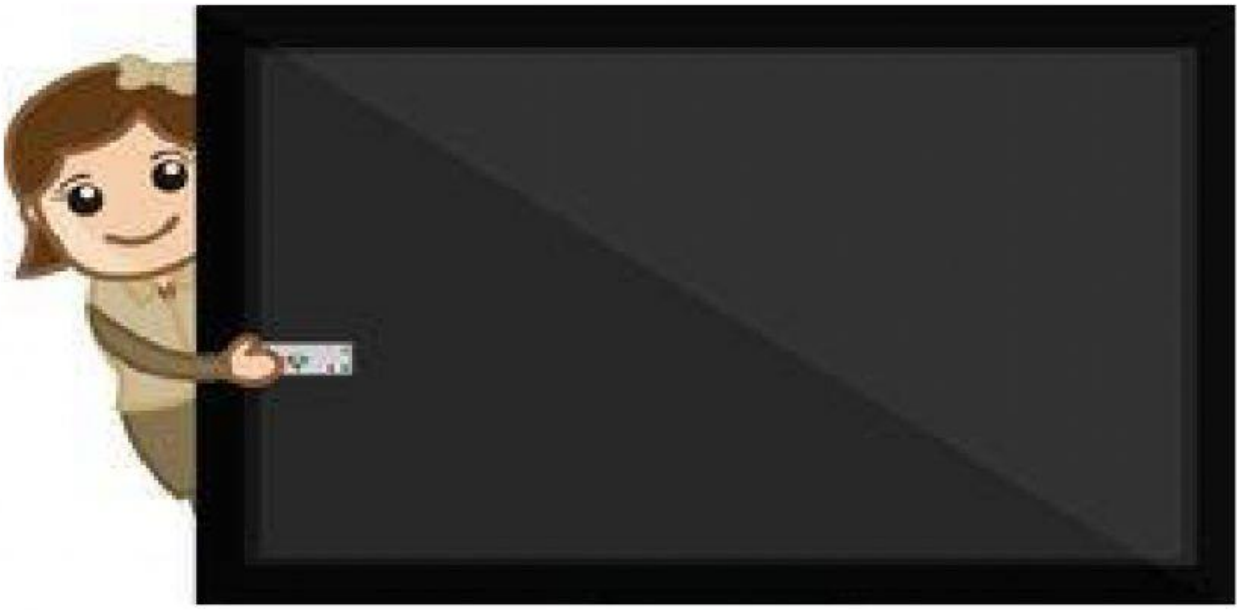

Watch the video and write the correct time underneath each clock

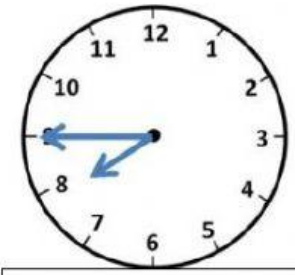

quarter to 8

7:45

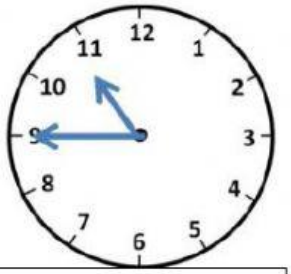

quarter to

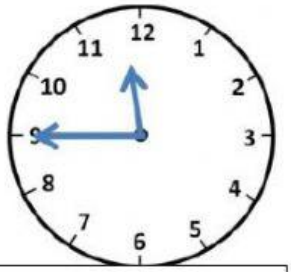

quarter to

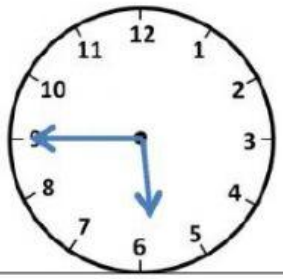

quarter to

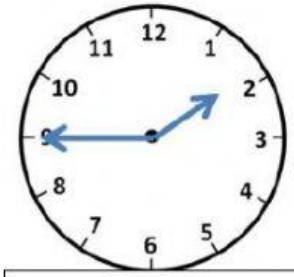

quarter to

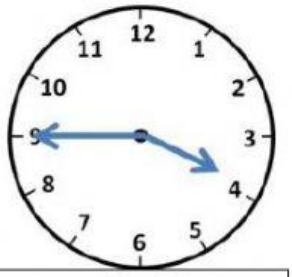

quarter to

BY TEACHER SURAIMAH

LIVEWORKSHEETS