แบบฝึกหัดคณิตศาสตร์

ชื่อ-นามสกุล ..... ชั้น..... เลขที่ .....

คำชี้แจง : จงบวกเลขต่อไปนี้

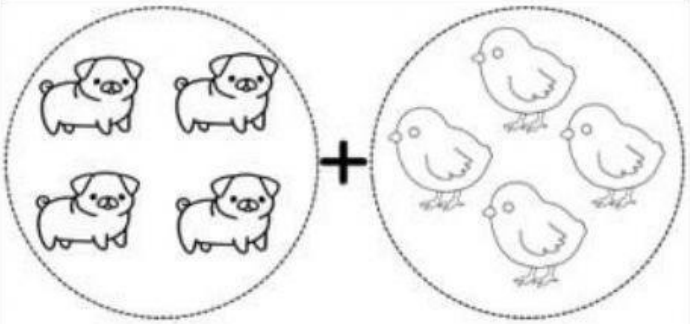

4	+	5	=	8

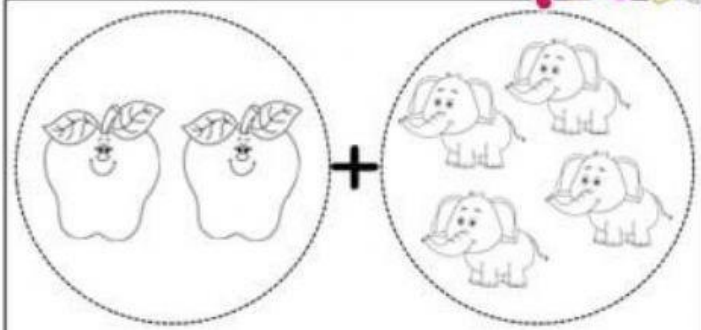

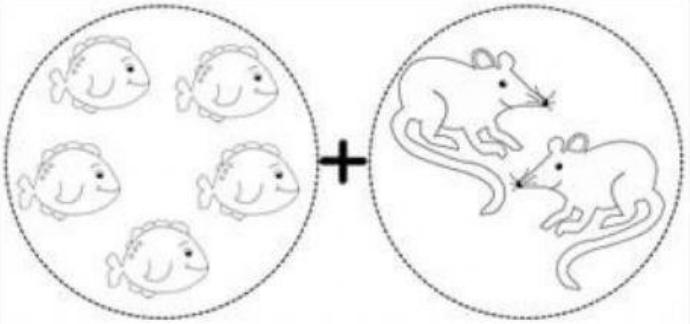

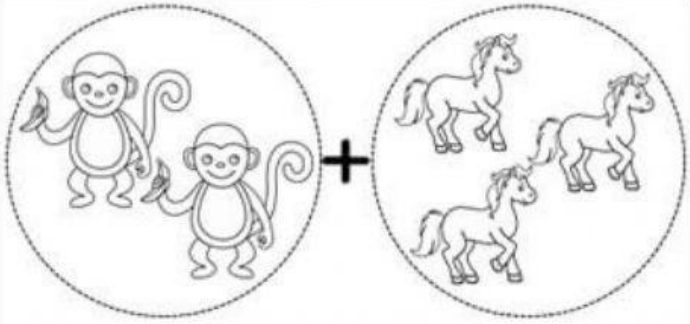

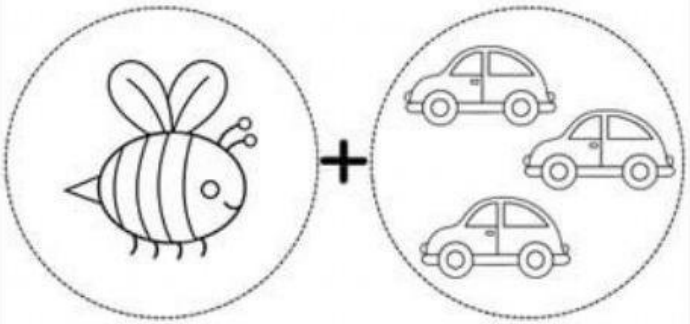

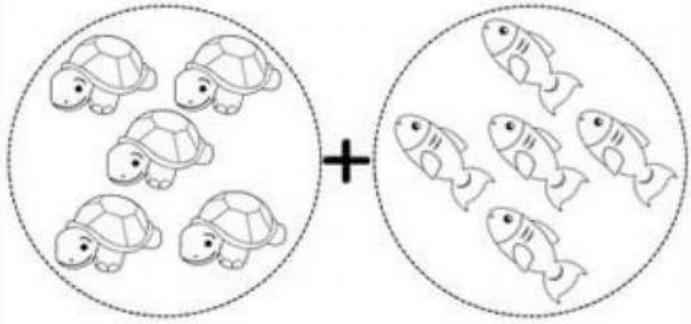

สื่อการสอน By Kids DD LIVEWORKSHEETS