Seri Mulia Sarjana
International School
Moulding Global Citizens

Numeracy Activity: Reception

Worksheet Title: Tell time by hour past the hour

Activity No: HBL Week 4

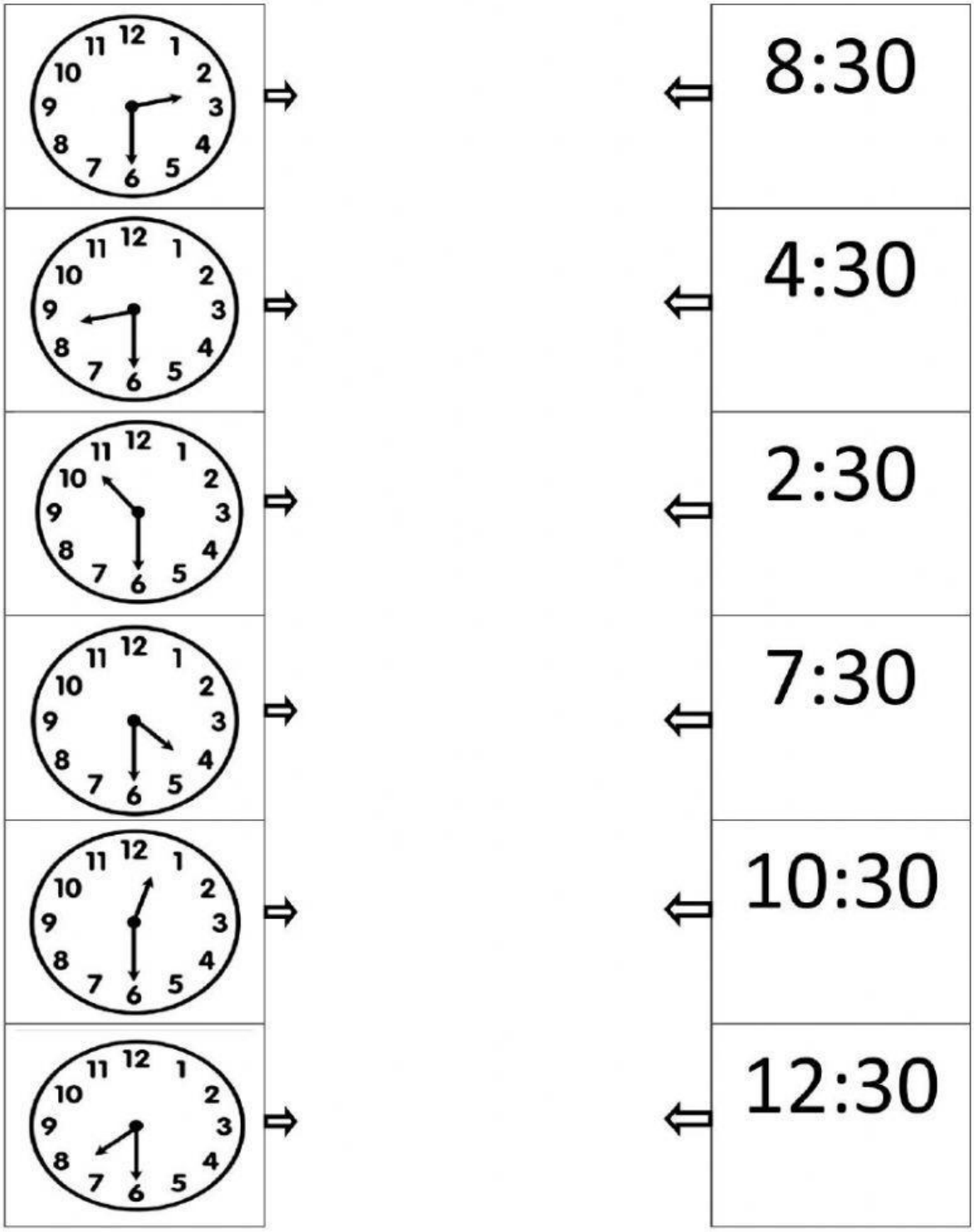

Draw a line and match to the correct time.

LIVEWORKSHEETS