## Applied practice

Write the time under the clock in **words and digital**:

| | | |
|---|---|---|
| 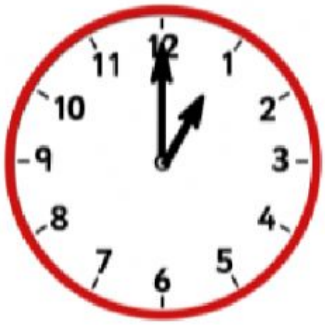 | 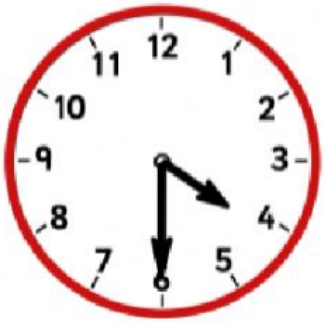 | 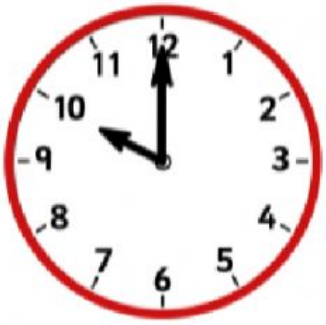 |
| | | |
| : | : | : |
| 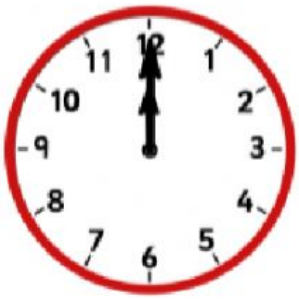 | 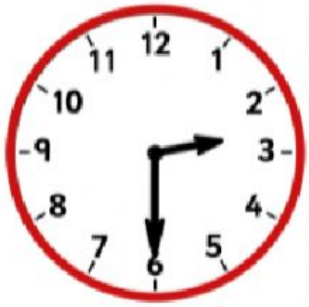 | 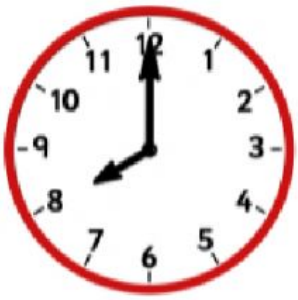 |
| | | |
| : | : | : |

LIVEWORKSHEETS

Fill in the blanks:

1. There are _____ minutes in **1 hour**.

2. There are _____ minutes in **half an hour**.

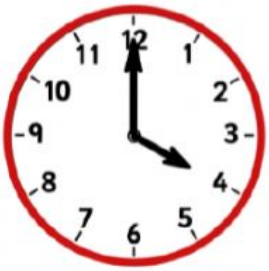

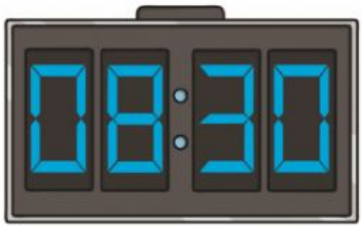

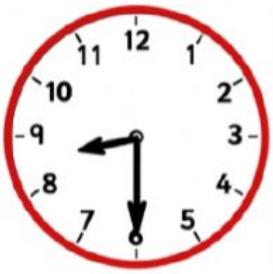

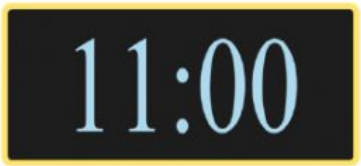

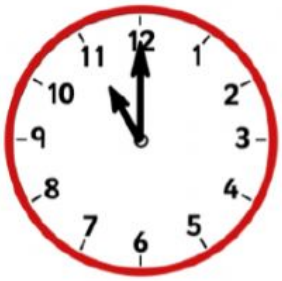

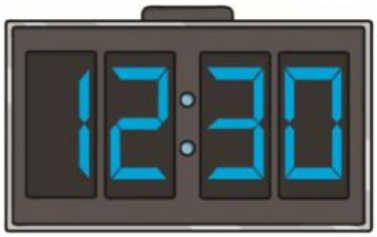

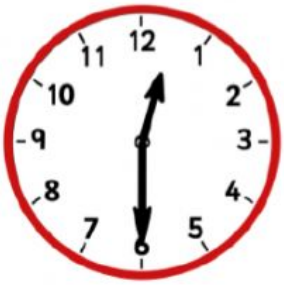

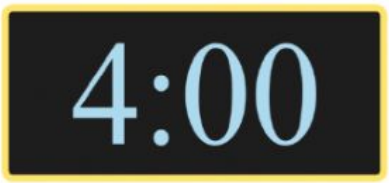

Match the digital time to the time on the analogue clock:

LIVEWORKSHEETS