What time is it?

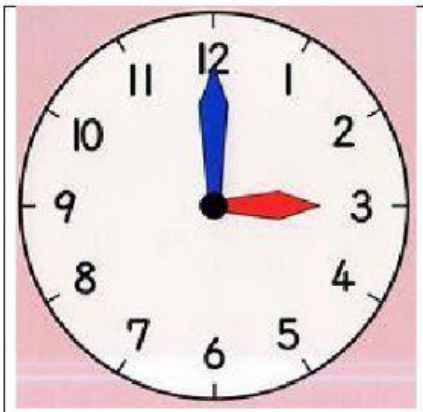

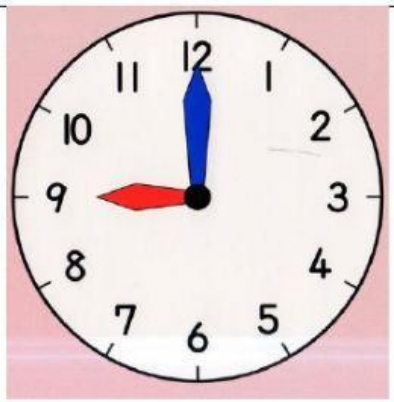

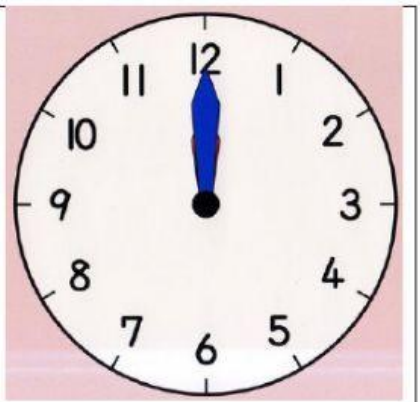

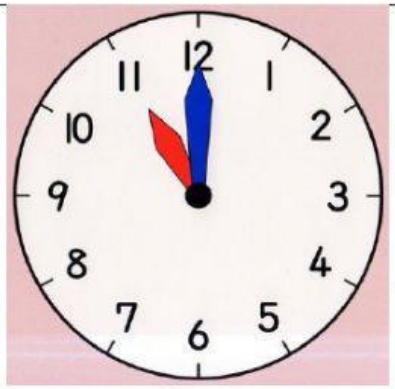

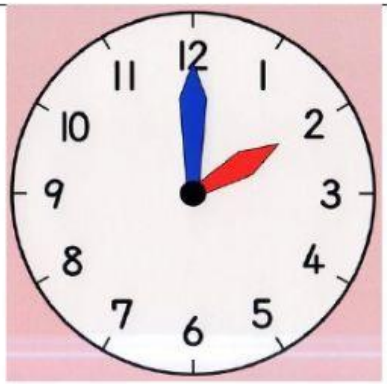

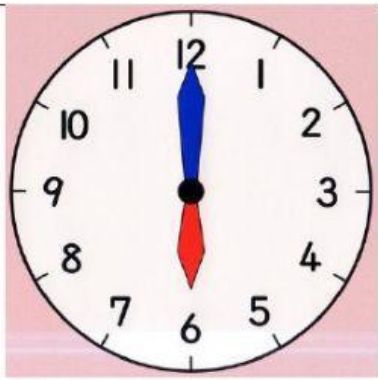

Write the correct time under each clock:

Match the digital time to the time written in words:

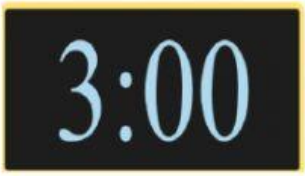

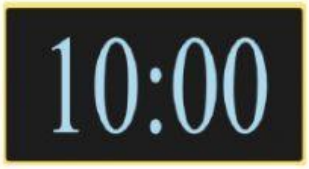

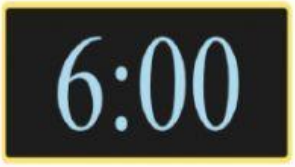

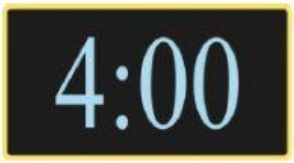

4 o'clock

10 o'clock

3 o'clock

6 o'clock

LIVEWORKSHEETS