Shape	_____ Number of sides	_____ Number of vertices
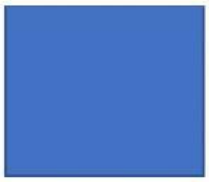		
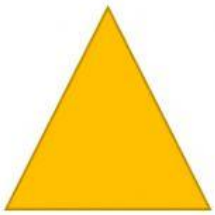		
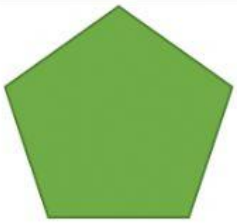		
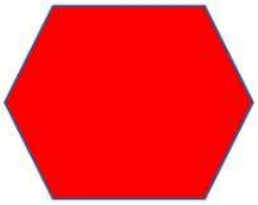		
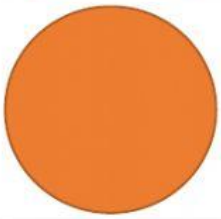		
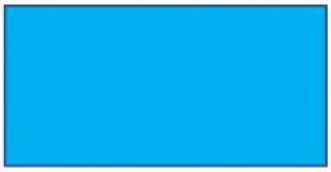		

LIVEWORKSHEETS

LIVEWORKSHEETS